WHAT'S THE TIME?

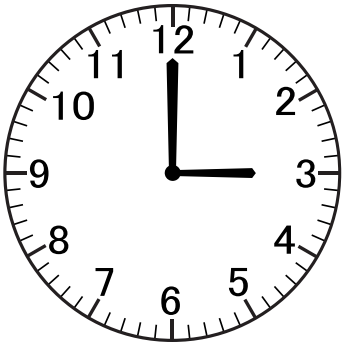

Write the time shown on the analog clocks:

:

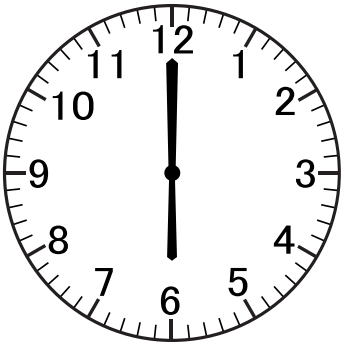

:

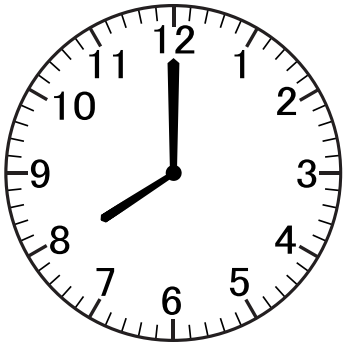

:

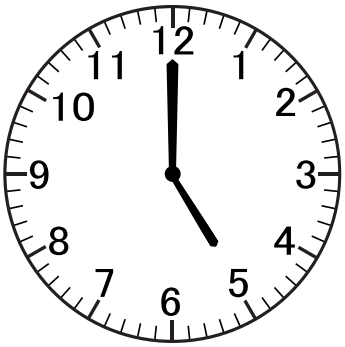

:

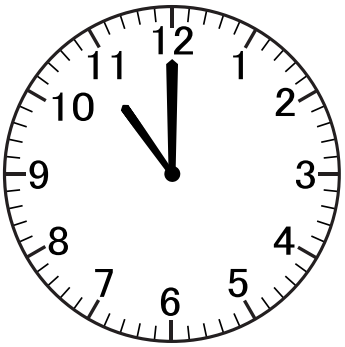

:

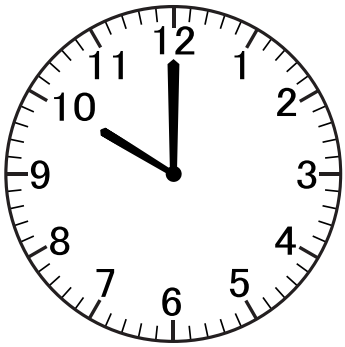

:

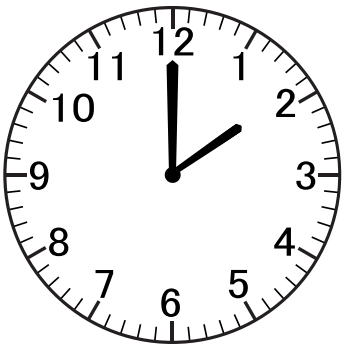

:

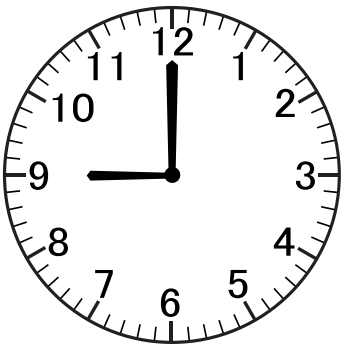

:

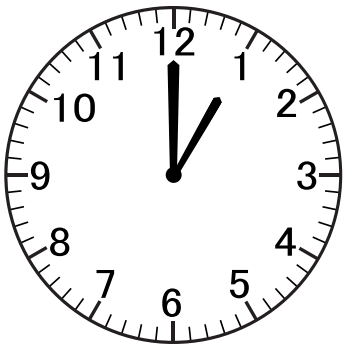

:

© LittleStarEducation.com. All rights reserved

WHAT`S THE TIME?

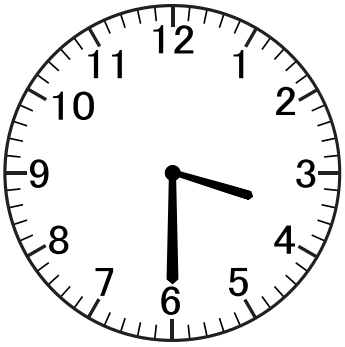

Write the time shown on the analog clocks:

:

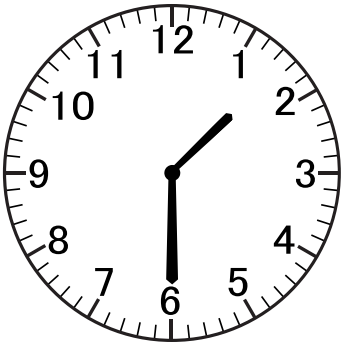

:

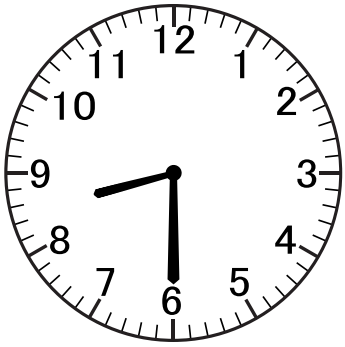

:

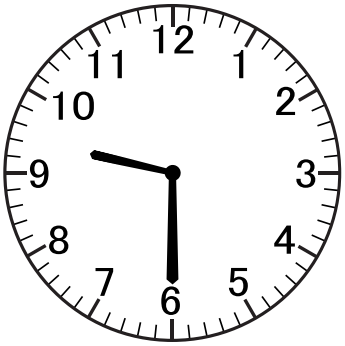

:

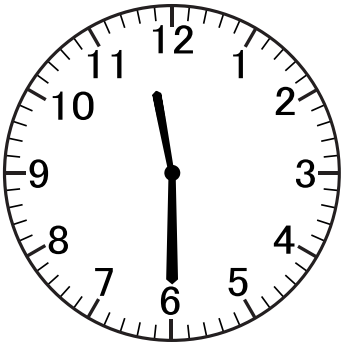

:

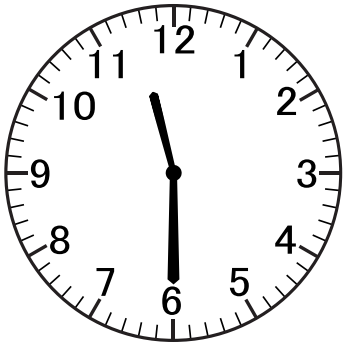

:

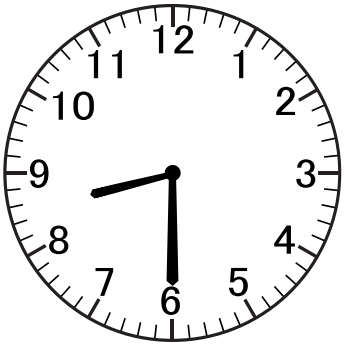

:

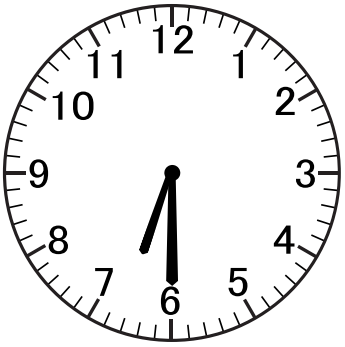

:

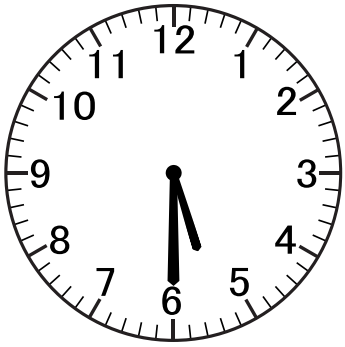

:

WHAT`S THE TIME?

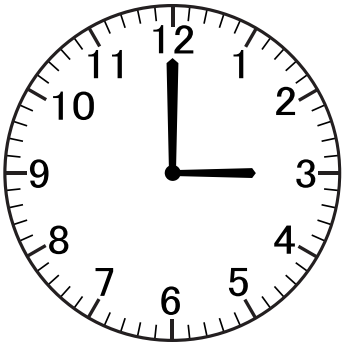

Write the time shown on the analog clocks:

:

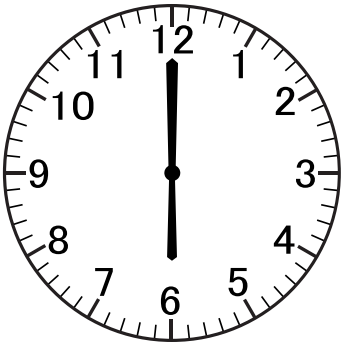

:

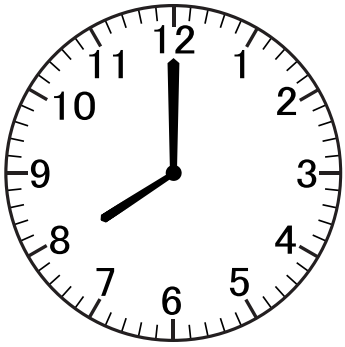

:

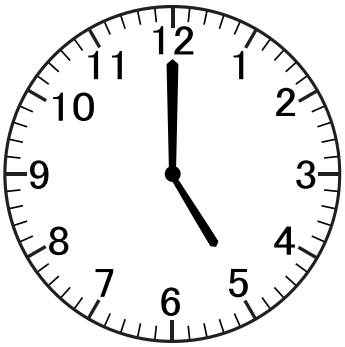

:

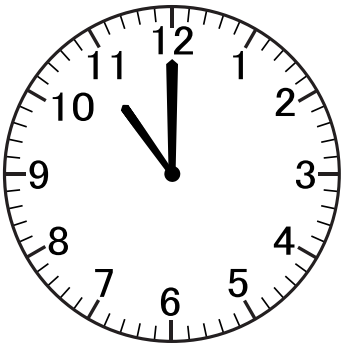

:

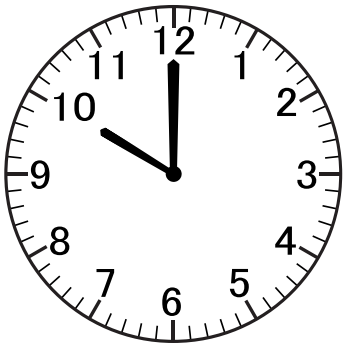

:

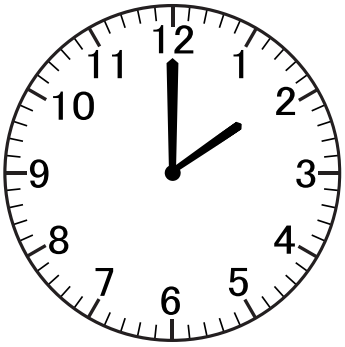

:

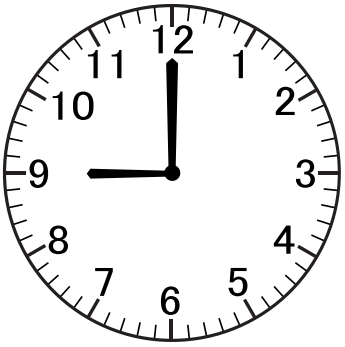

:

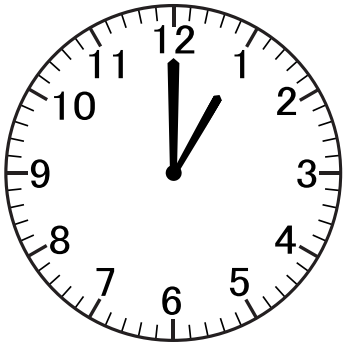

:

WHAT'S THE TIME?

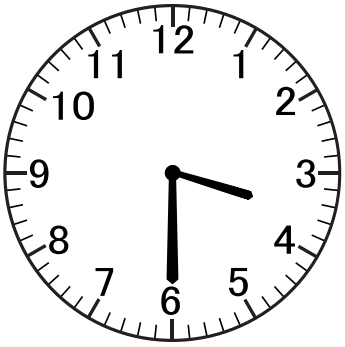

Write the time shown on the analog clocks:

:

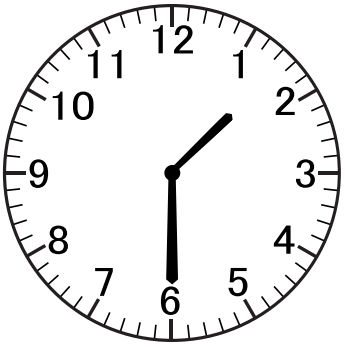

:

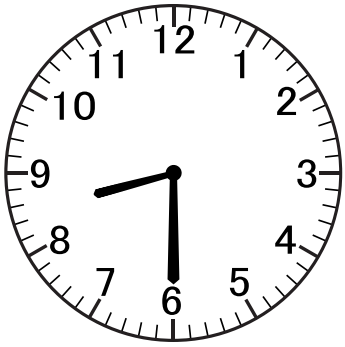

:

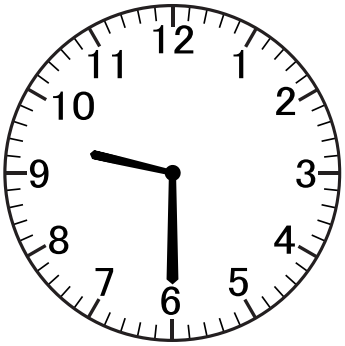

:

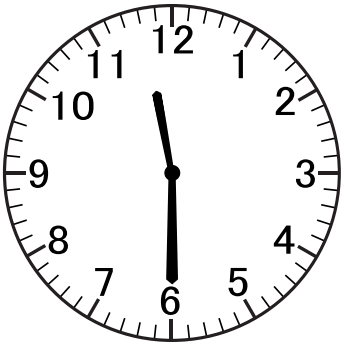

:

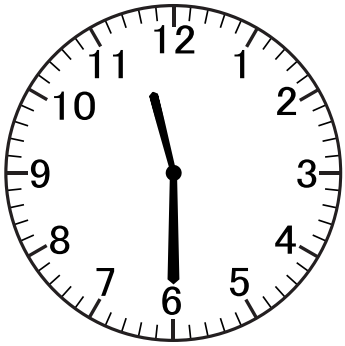

:

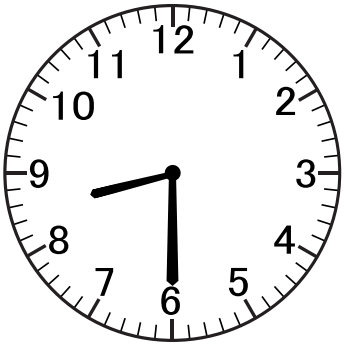

:

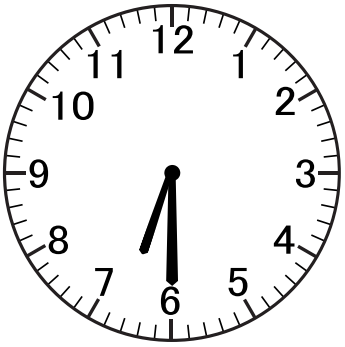

:

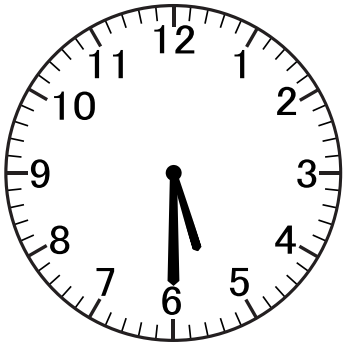

: