Math in Motion: Word Problems

Name:.....

Date:.....

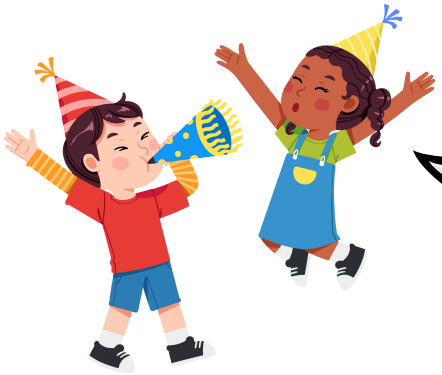

You need to solve two steps to answer each question. You might need to add or subtract. Write your final answer in the box.

There are **25** balloons. **10** pop. **6** more are blown up.

How many balloons are there now?

A birthday cake has **12** candles. **4** are blown out. Then **3** new ones are added.

How many candles are lit now?

18 goody bags are ready. **7** are given out. **4** more are made.

How many goody bags are ready now?

© LittleStarEducation.com. All rights reserved