Name: Date:

Telling Time

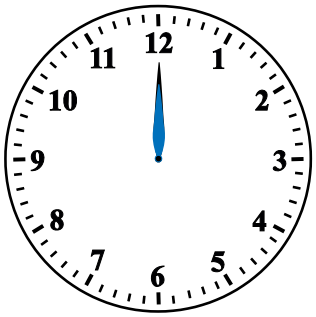

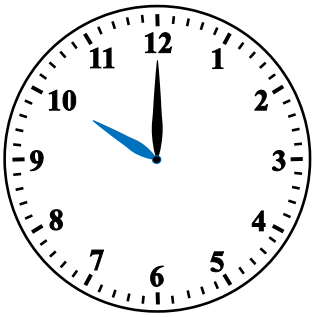

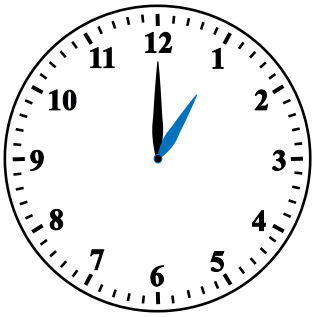

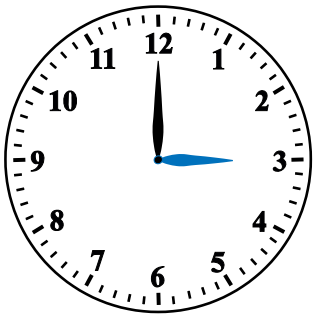

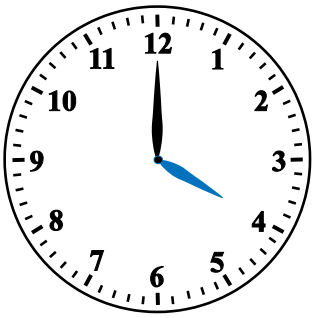

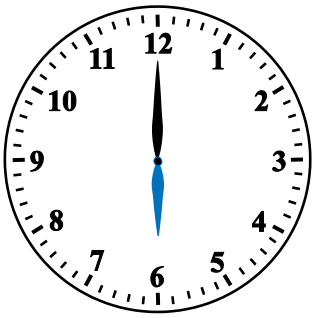

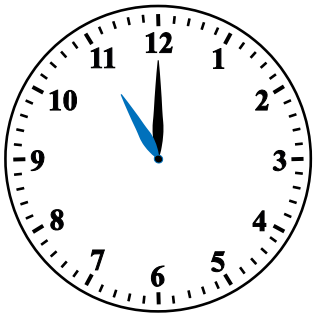

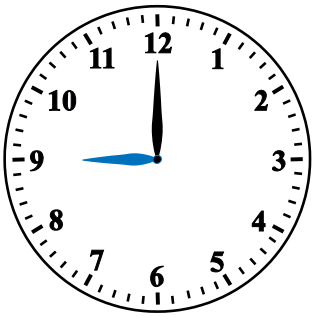

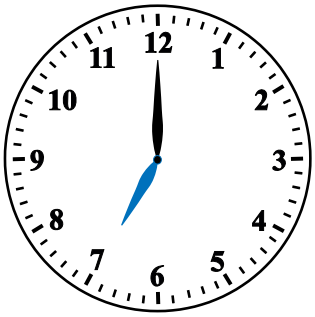

Below each clock, write the correct time.

© LittleStarEducation.com. All rights reserved

Name: Answer Key Date:

Telling Time

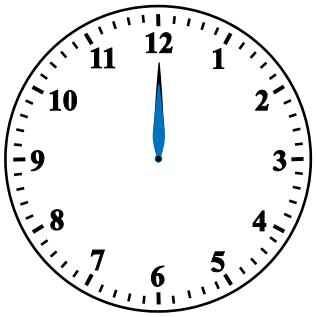

Below each clock, write the correct time.

12:00

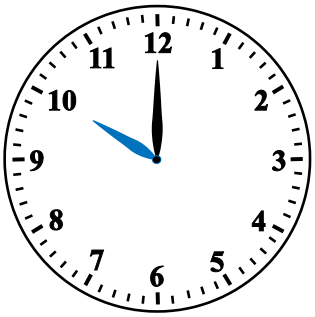

10:00

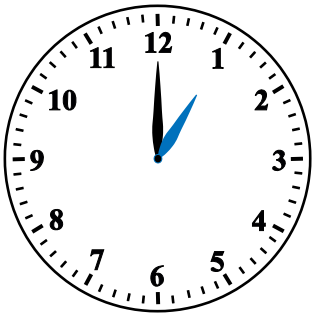

1:00

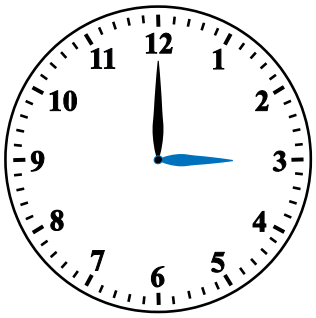

3:00

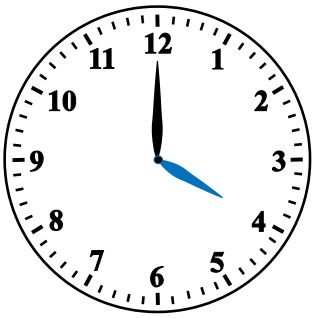

4:00

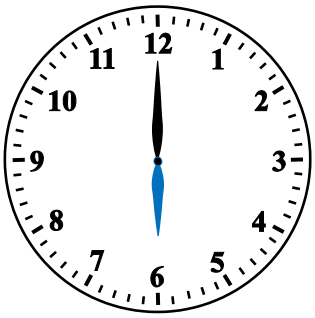

6:00

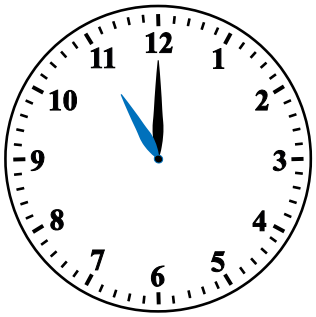

11:00

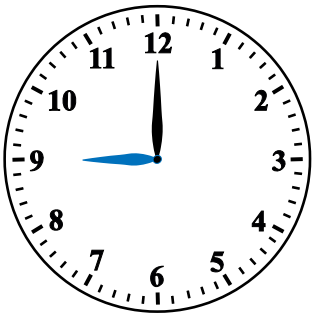

9:00

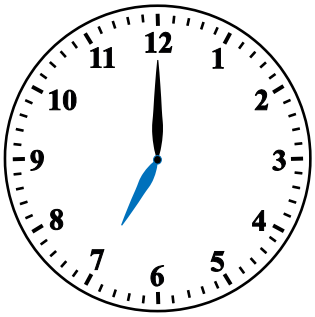

7:00

© LittleStarEducation.com. All rights reserved