Name: _____ **Date:** _____

Basic Addition with Pictures

Directions: Count the pictures. Add them. Write the answer clearly.

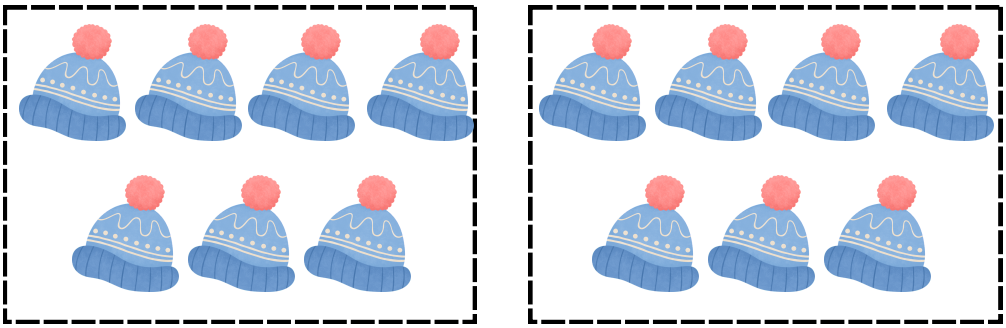

7 + 3 = ☐

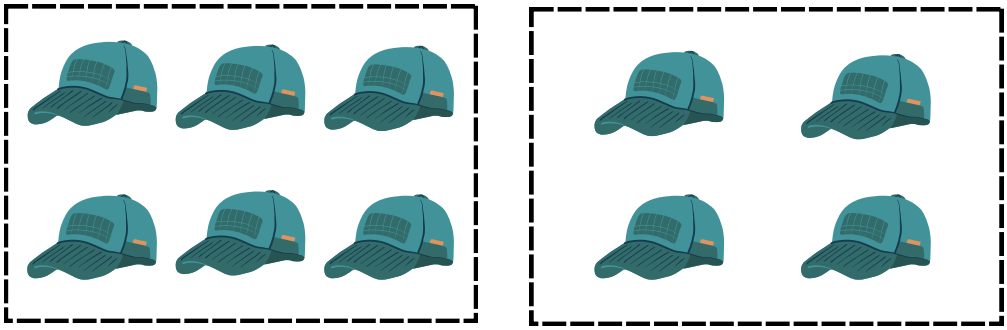

6 + 4 = ☐

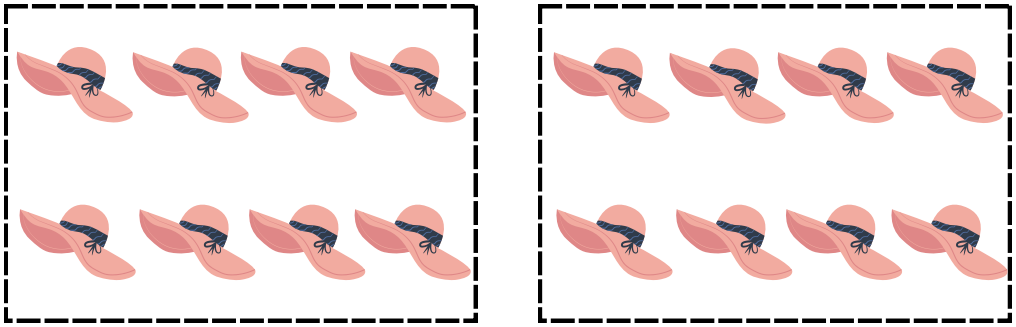

8 + 8 = ☐

© LittleStarEducation.com. All rights reserved

Name: _____ **Date:** _____

Basic Addition with Pictures

Directions: Count the pictures. Add them. Write the answer clearly.

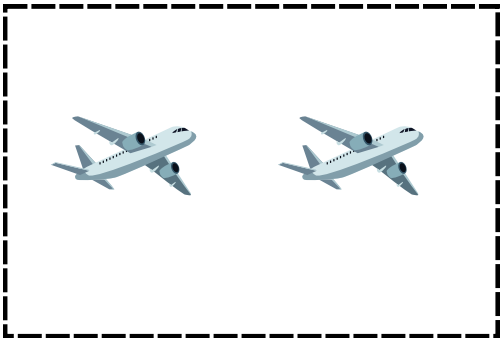

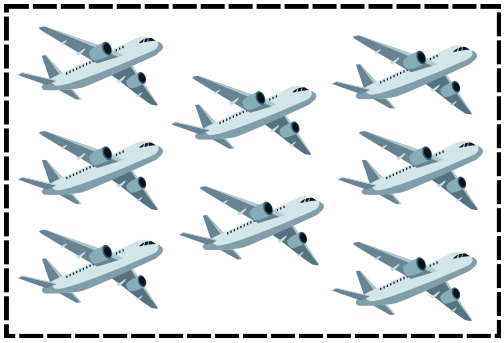

2 + 8 = ☐

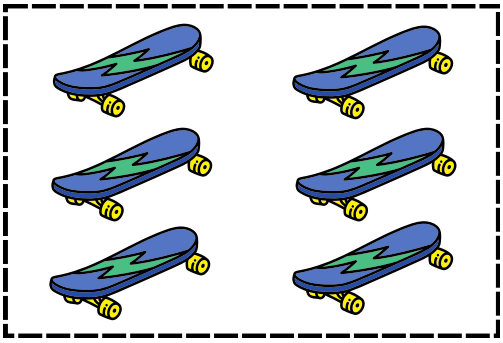

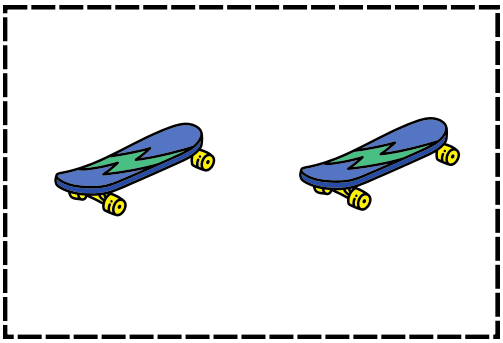

6 + 2 = ☐

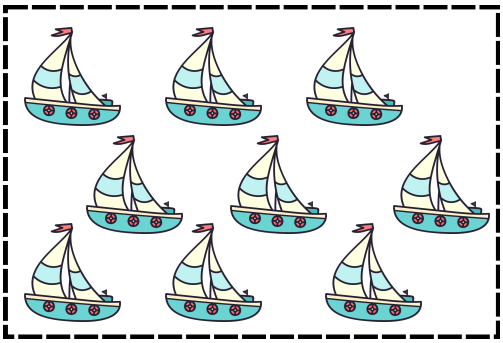

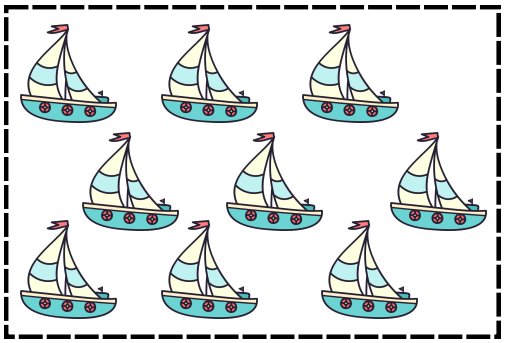

9 + 9 = ☐

© LittleStarEducation.com. All rights reserved

Name: _____ **Date:** _____

Basic Addition with Pictures

Directions: Count the pictures. Add them. Write the answer clearly.

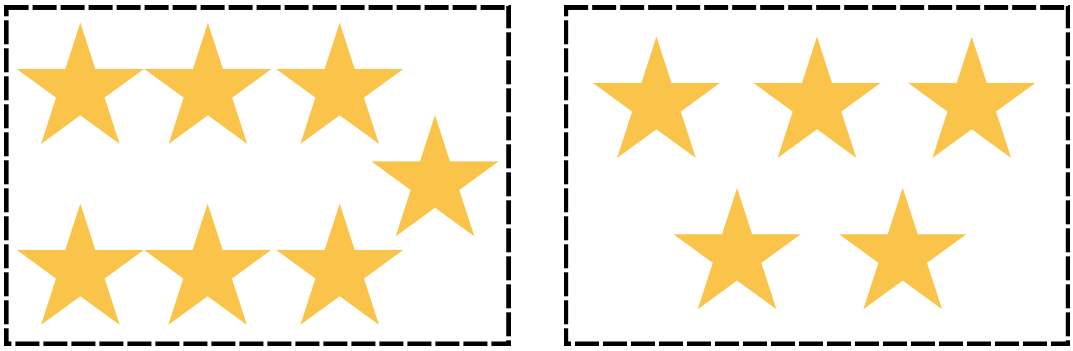

7 + 5 = ☐

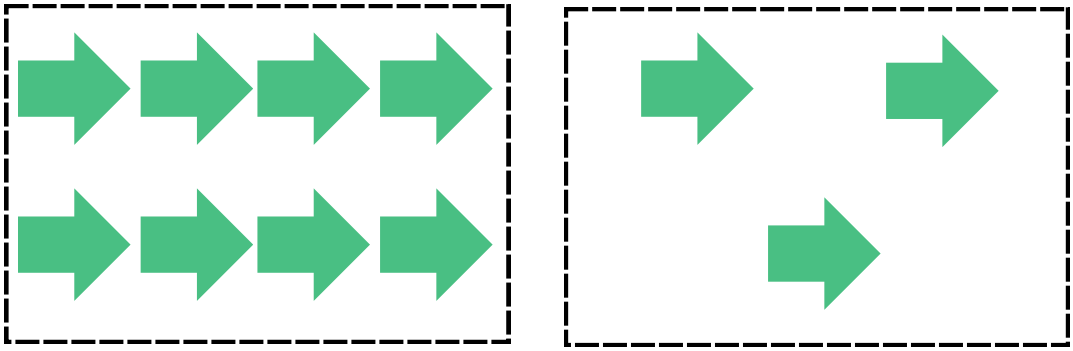

8 + 3 = ☐

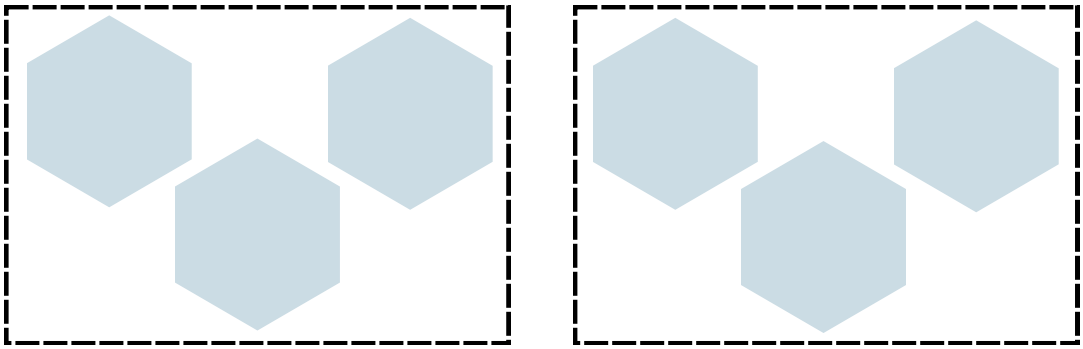

3 + 3 = ☐

© LittleStarEducation.com. All rights reserved

Name: _____ **Date:** _____

Basic Addition with Pictures

Directions: Count the pictures. Add them. Write the answer clearly.

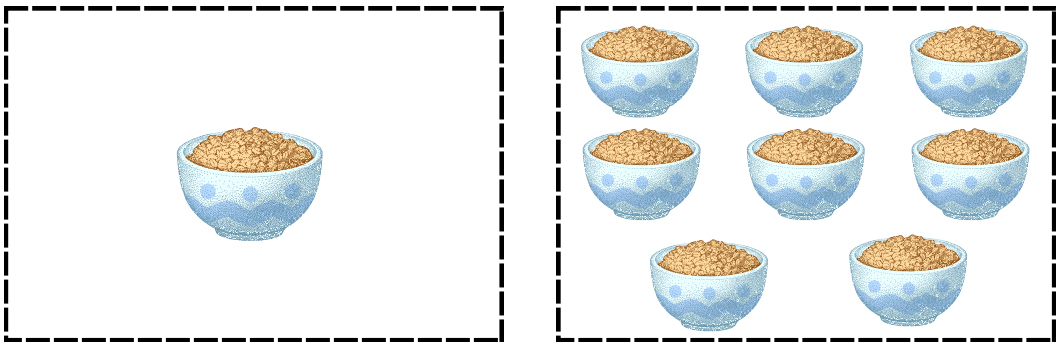

1 + 8 = ☐

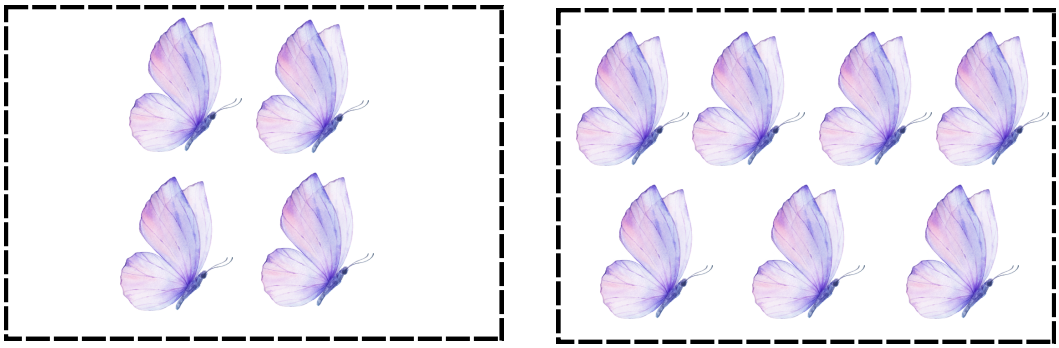

4 + 7 = ☐

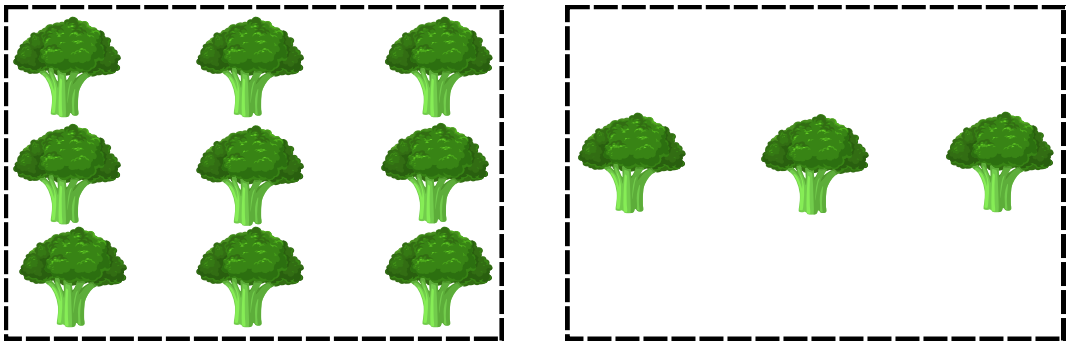

9 + 3 = ☐

© LittleStarEducation.com. All rights reserved

Name: _____ **Date:** _____

Basic Addition with Pictures

Directions: Count the pictures. Add them. Write the answer clearly.

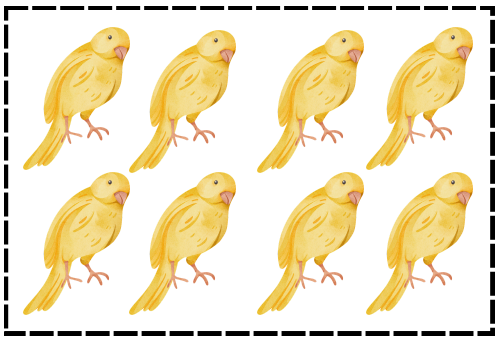

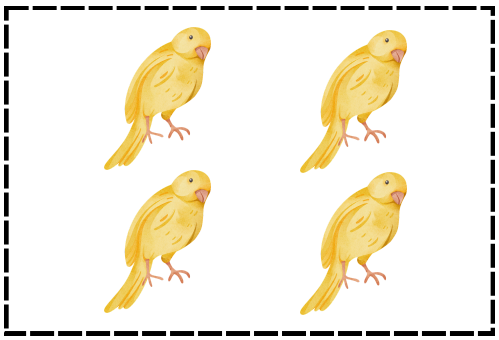

8 + 4 = ☐

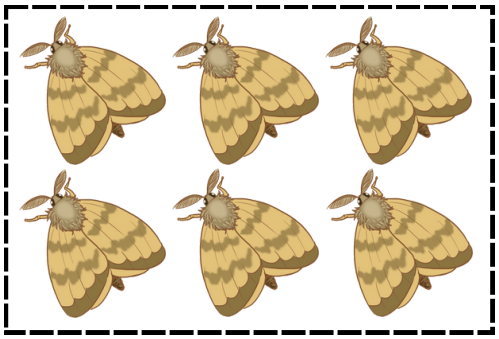

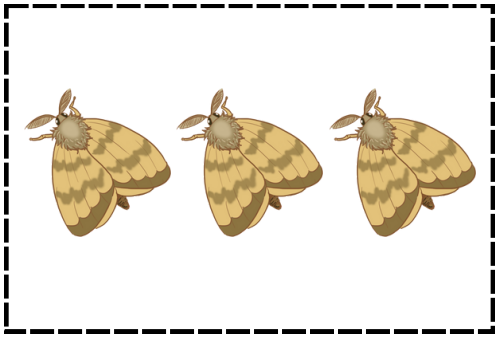

6 + 3 = ☐

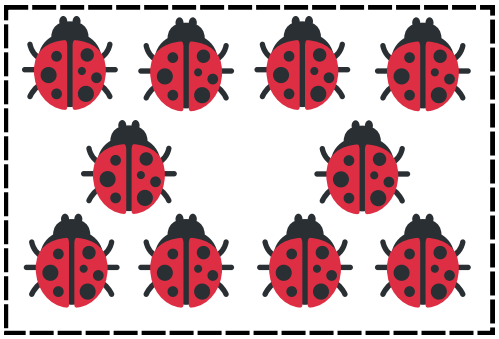

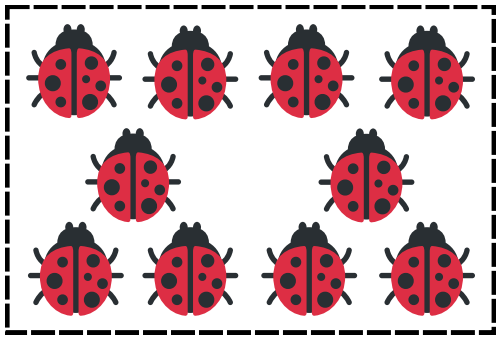

10 + 10 = ☐

© LittleStarEducation.com. All rights reserved