Name: _____ **Date:** _____

Basic Addition with Pictures

Directions: Count the pictures. Add them. Write the answer clearly.

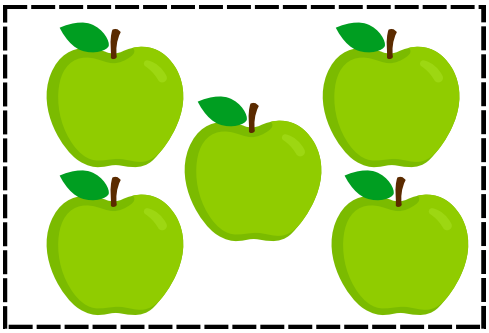

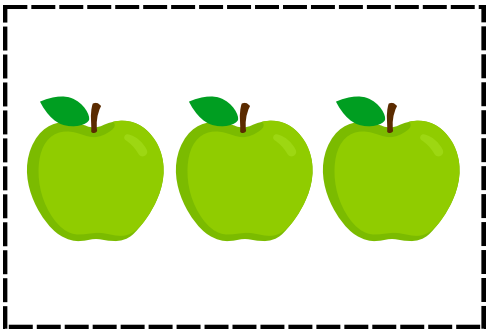

5 + 3 = ☐

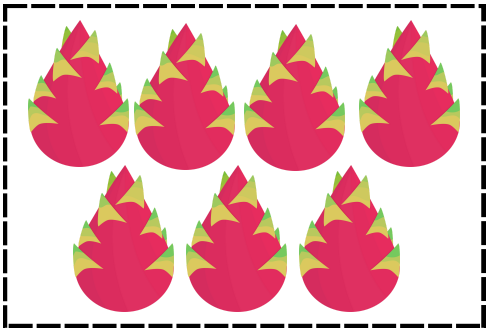

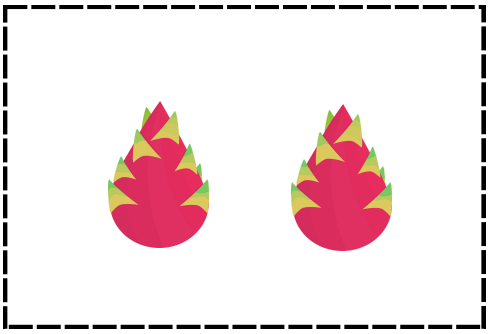

7 + 2 = ☐

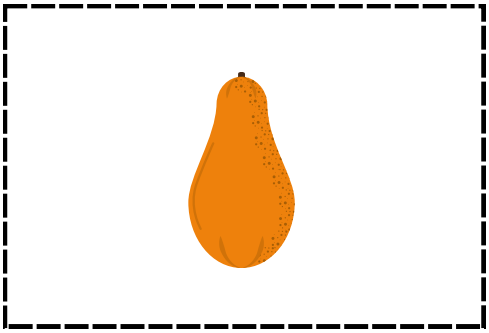

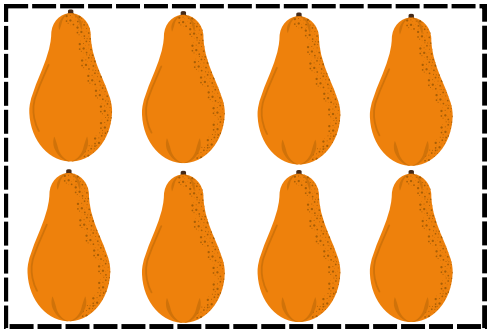

1 + 8 = ☐

© LittleStarEducation.com. All rights reserved

Name: _____ **Date:** _____

Basic Addition with Pictures

Directions: Count the pictures. Add them. Write the answer clearly.

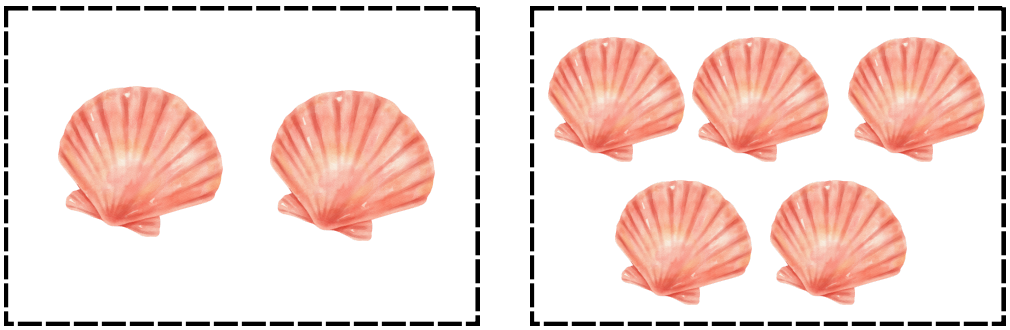

2 + 5 = ☐

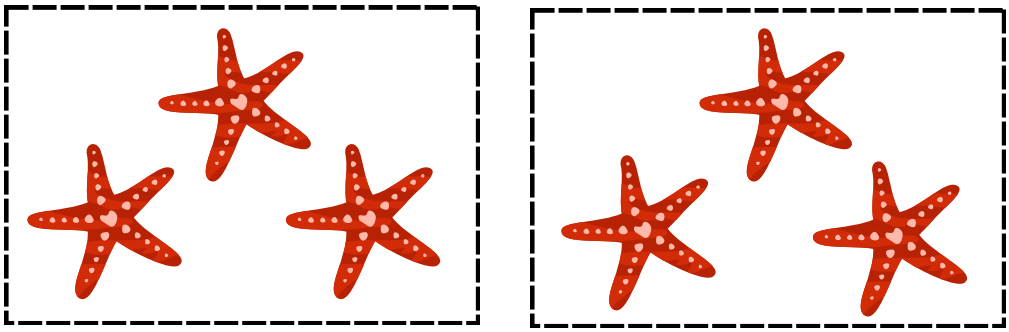

3 + 3 = ☐

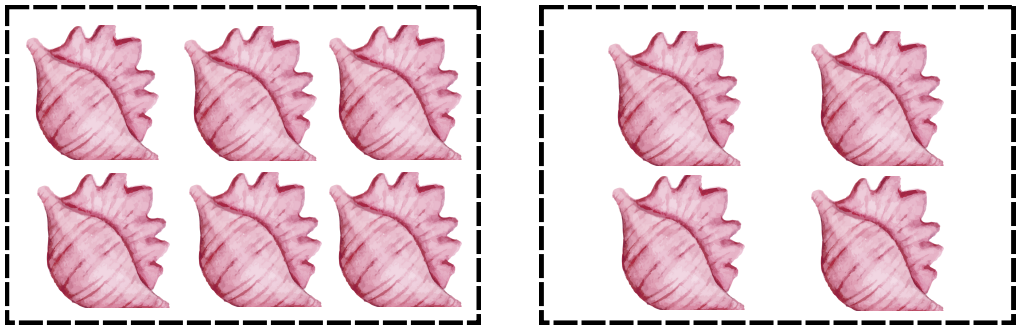

6 + 4 = ☐

© LittleStarEducation.com. All rights reserved

Name: _____ **Date:** _____

Basic Addition with Pictures

Directions: Count the pictures. Add them. Write the answer clearly.

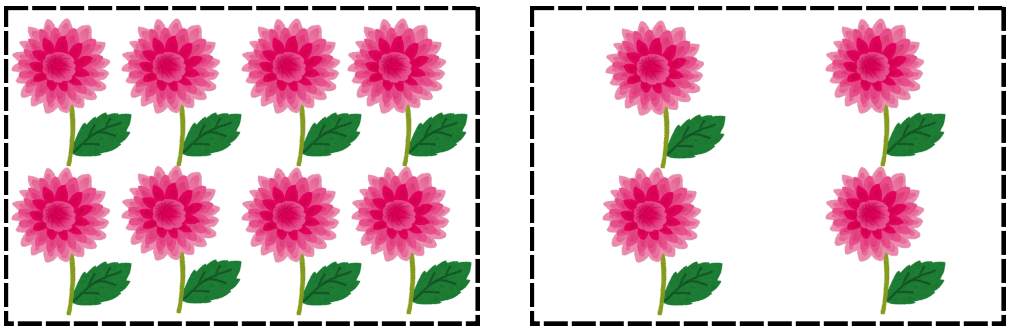

8 + 4 = ☐

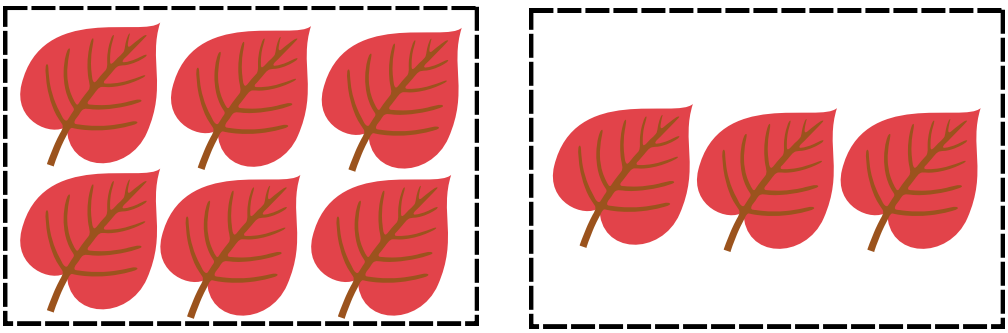

6 + 3 = ☐

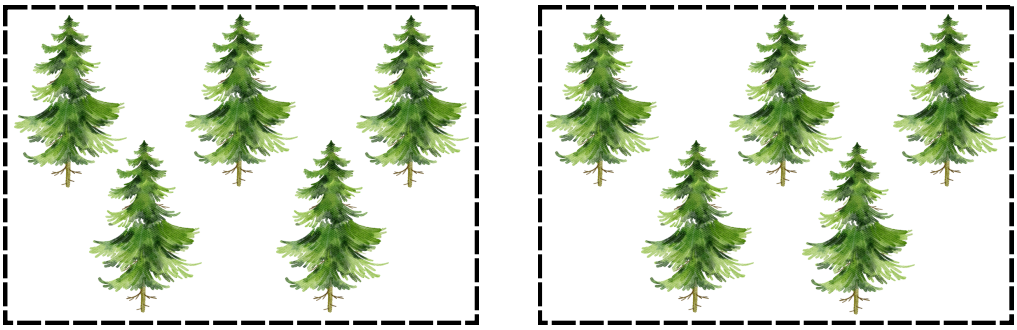

5 + 5 = ☐

© LittleStarEducation.com. All rights reserved

Name: _____ **Date:** _____

Basic Addition with Pictures

Directions: Count the pictures. Add them. Write the answer clearly.

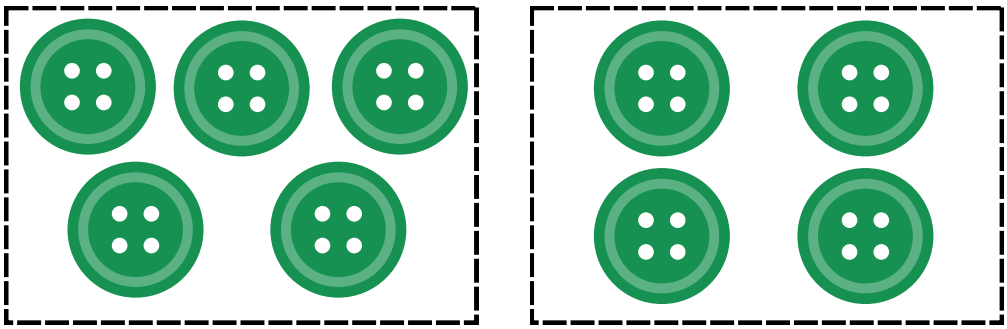

5 + 4 = ☐

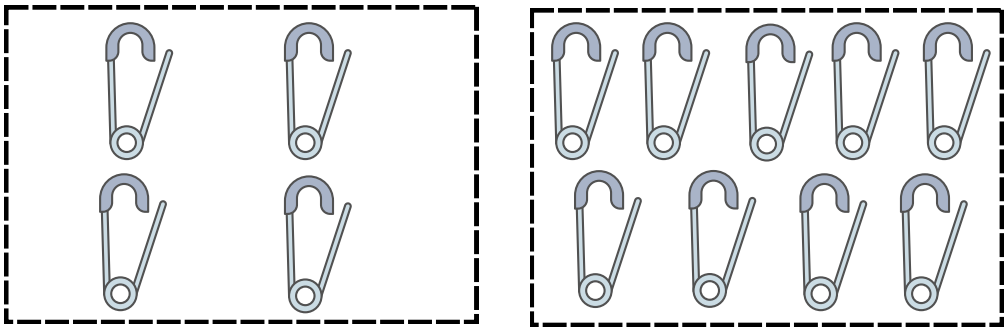

4 + 7 = ☐

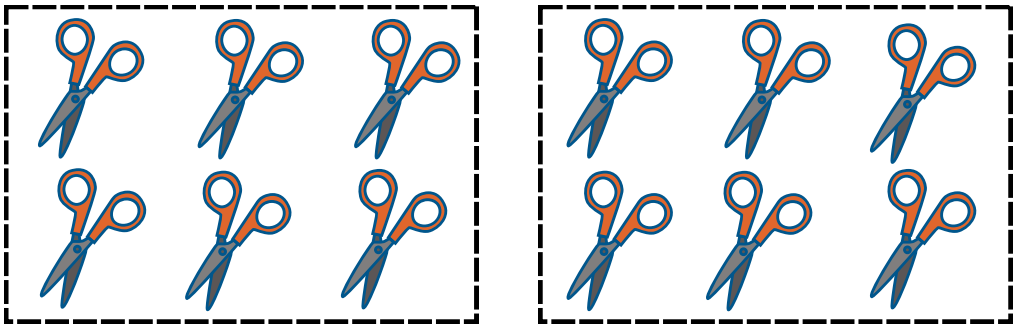

6 + 6 = ☐

© LittleStarEducation.com. All rights reserved

Name: _____ **Date:** _____

Basic Addition with Pictures

Directions: Count the pictures. Add them. Write the answer clearly.

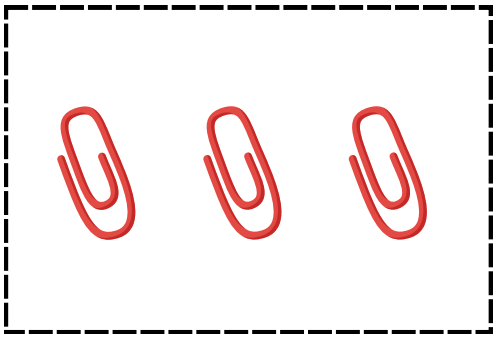

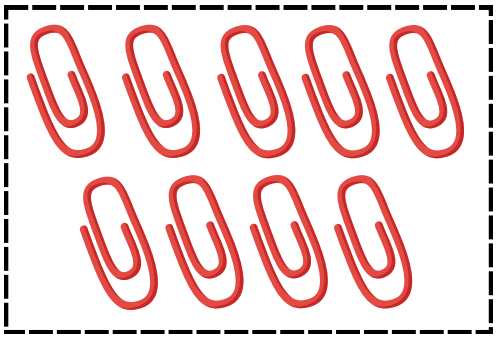

3 + 9 = ☐

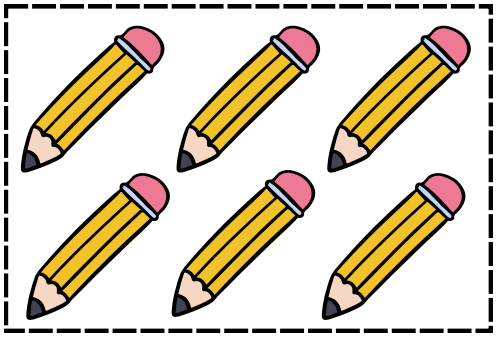

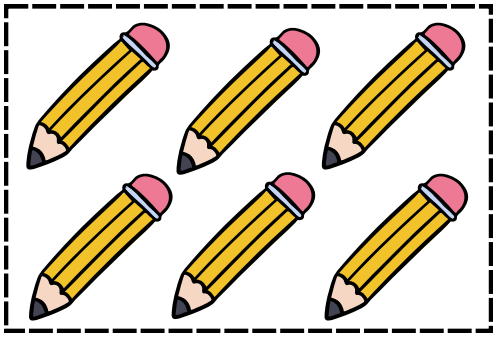

6 + 5 = ☐

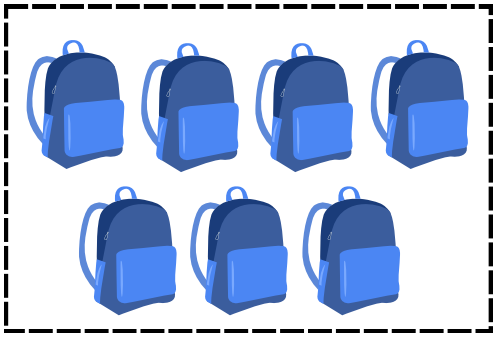

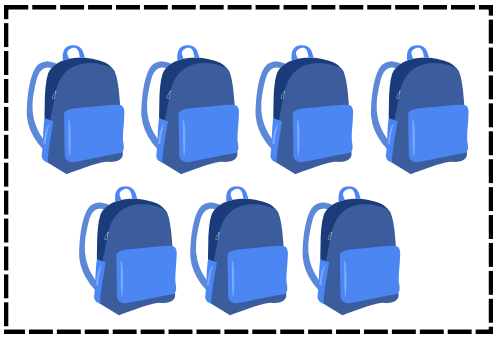

7 + 7 = ☐

© LittleStarEducation.com. All rights reserved