Name: _____ **Date:** _____

Basic Addition with Pictures

Directions: Count the pictures. Add them. Write the answer clearly.

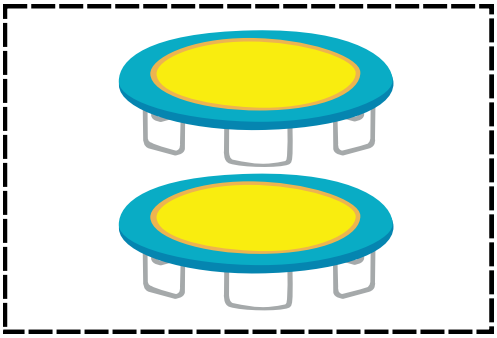

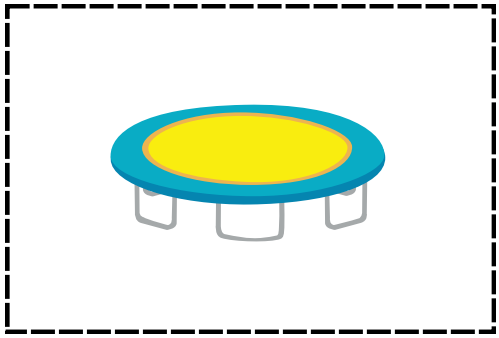

2 + 1 = ☐

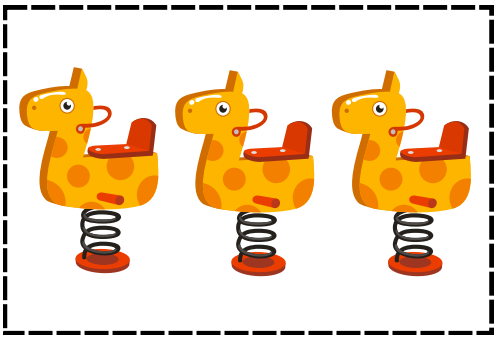

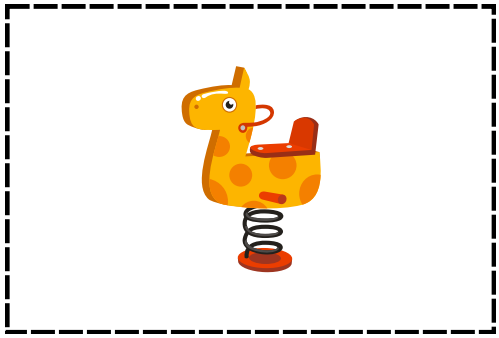

3 + 1 = ☐

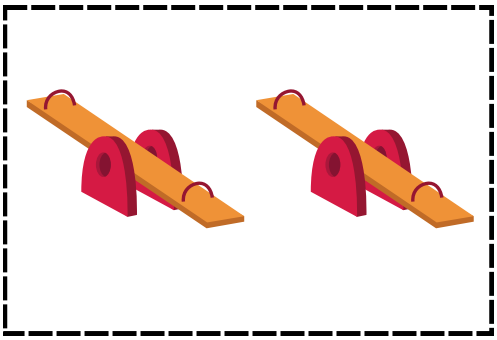

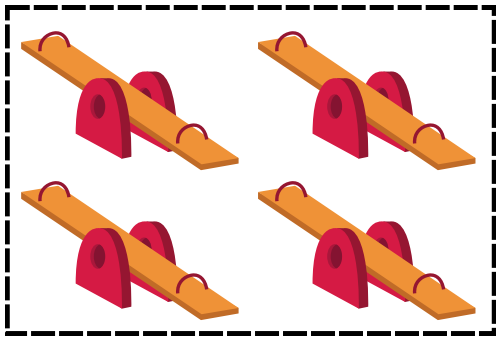

2 + 4 = ☐

© LittleStarEducation.com. All rights reserved

Name: _____ **Date:** _____

Basic Addition with Pictures

Directions: Count the pictures. Add them. Write the answer clearly.

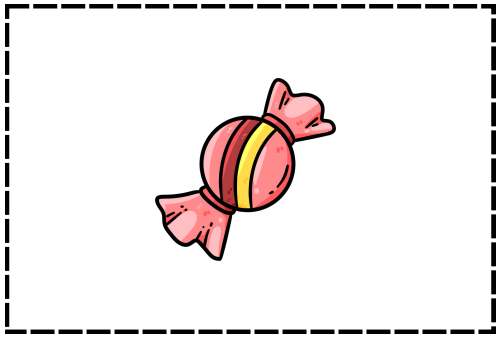

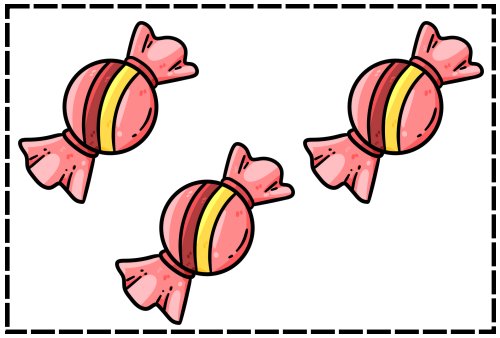

1 + 3 = ☐

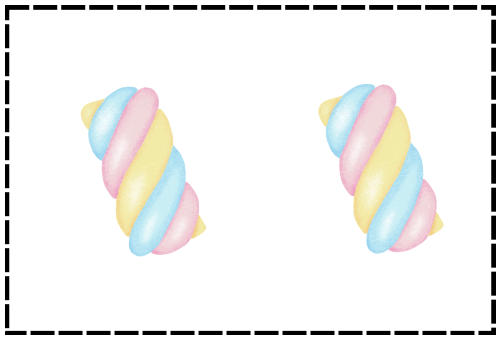

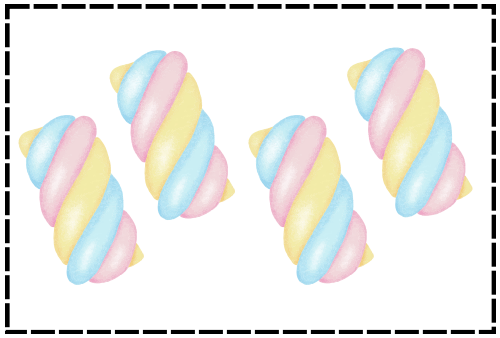

2 + 4 = ☐

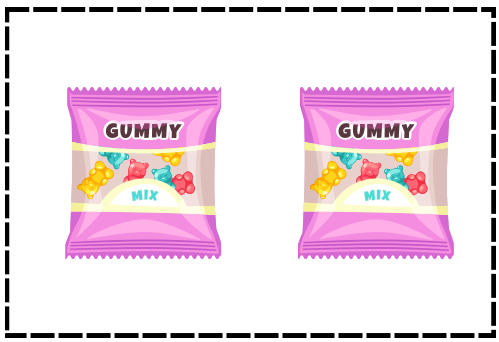

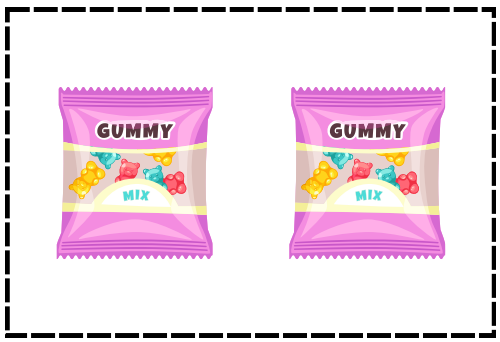

2 + 2 = ☐

© LittleStarEducation.com. All rights reserved

Name: _____ **Date:** _____

Basic Addition with Pictures

Directions: Count the pictures. Add them. Write the answer clearly.

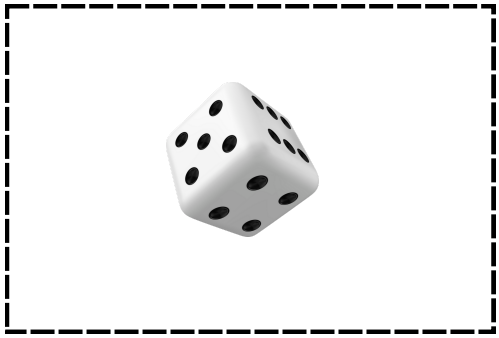

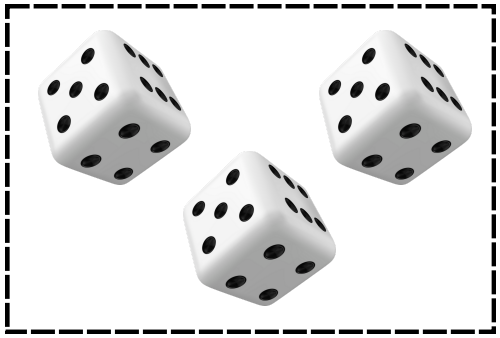

1 + 3 = ☐

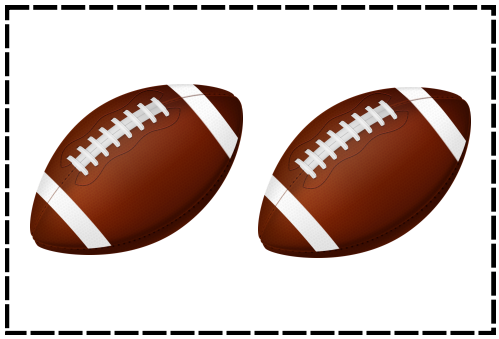

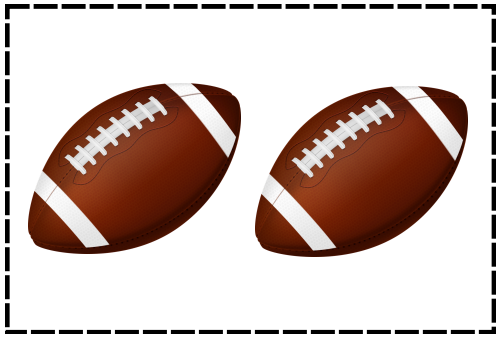

2 + 2 = ☐

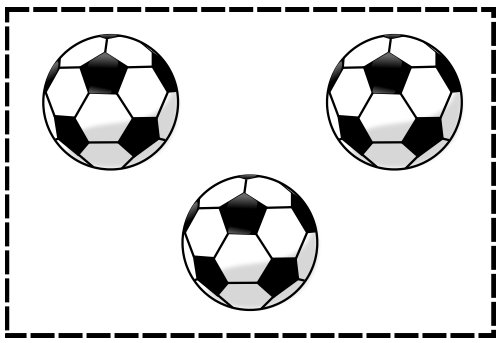

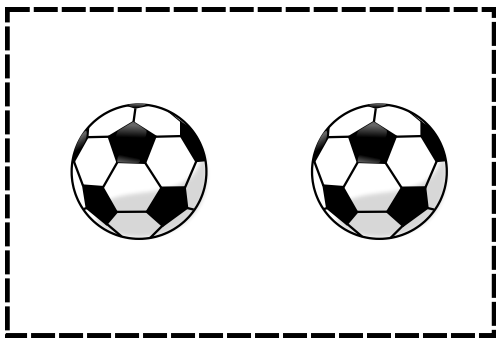

3 + 2 = ☐

© LittleStarEducation.com. All rights reserved

Name: _____ **Date:** _____

Basic Addition with Pictures

Directions: Count the pictures. Add them. Write the answer clearly.

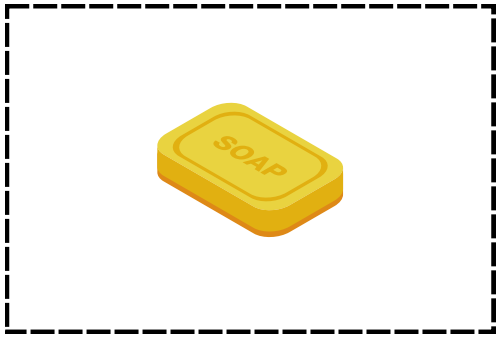

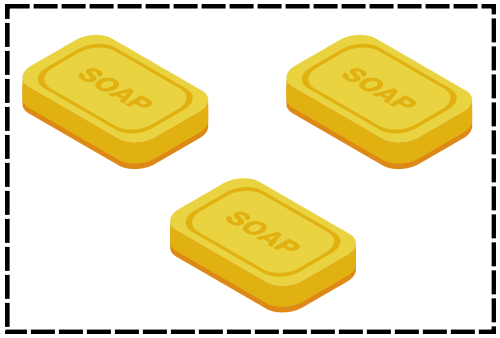

1 + 3 = ☐

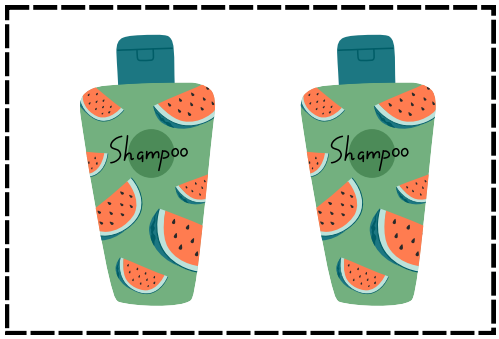

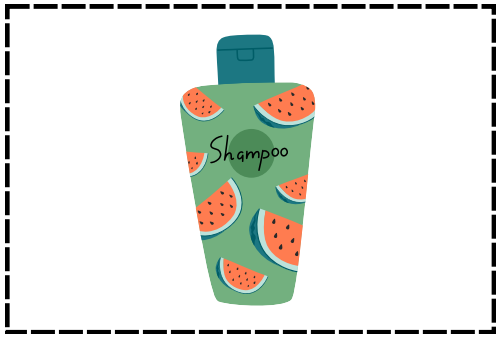

2 + 1 = ☐

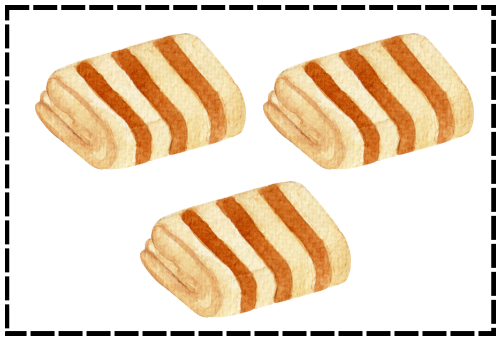

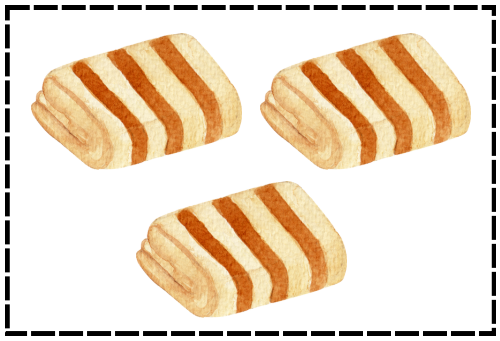

3 + 3 = ☐

© LittleStarEducation.com. All rights reserved

Name: _____ **Date:** _____

Basic Addition with Pictures

Directions: Count the pictures. Add them. Write the answer clearly.

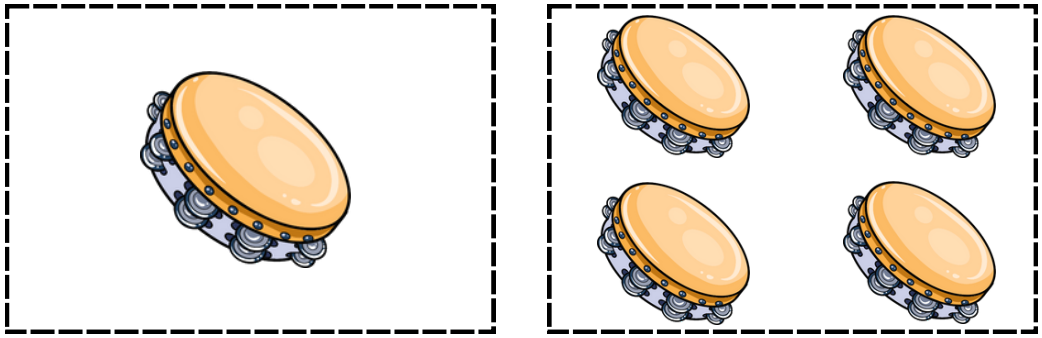

1 + 4 = ☐

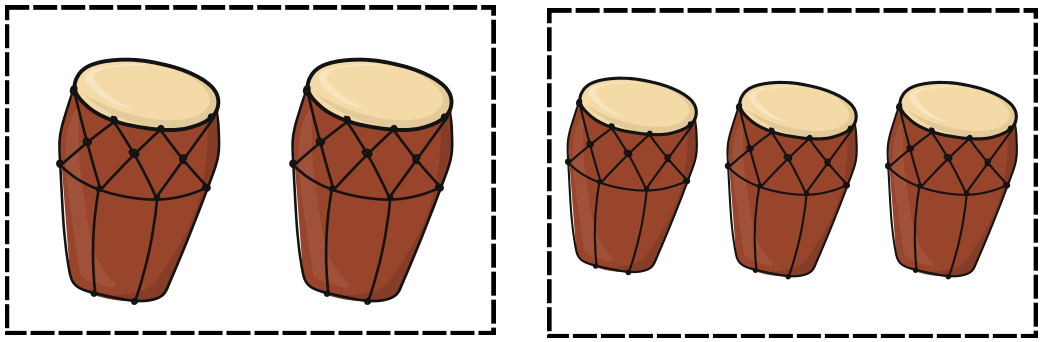

2 + 3 = ☐

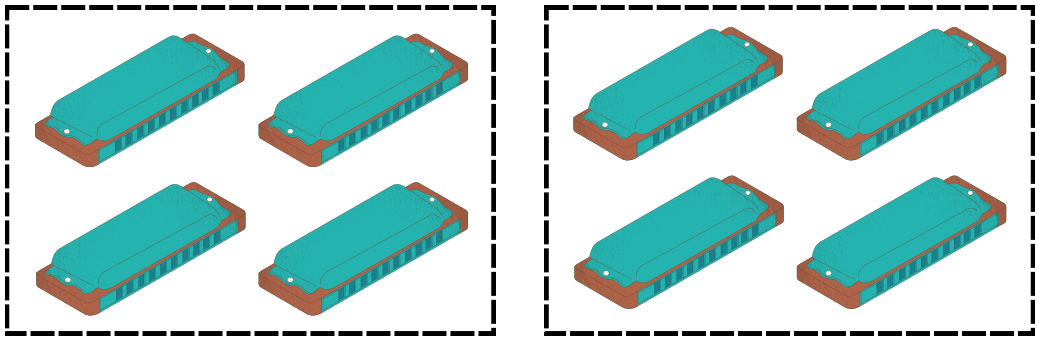

4 + 4 = ☐

© LittleStarEducation.com. All rights reserved