Name:_____Date:_____

ADDITION

Solve and write the sum.

+ 2

12	14
15	
11	
16	
18	

+ 3

17	
12	
16	
15	
14	

+ 4

14	
16	
12	
11	
13	

+ 5

13	
11	
14	
15	
12	

© LittleStarEducation.com. All rights reserved