NUMBER &ALGEBRA

FRACTIONS

Name: _____

Date: _____

Outcome: Represents and models halves, quarters and eighths

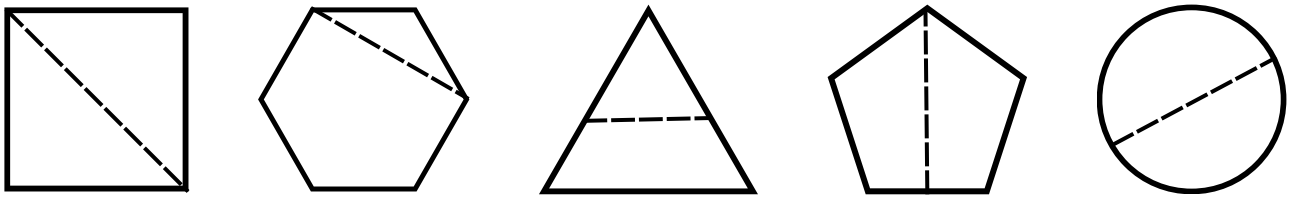

Colour only the shapes where the dotted line represents two halves:

Circle only the shapes where half of the shape is shaded:

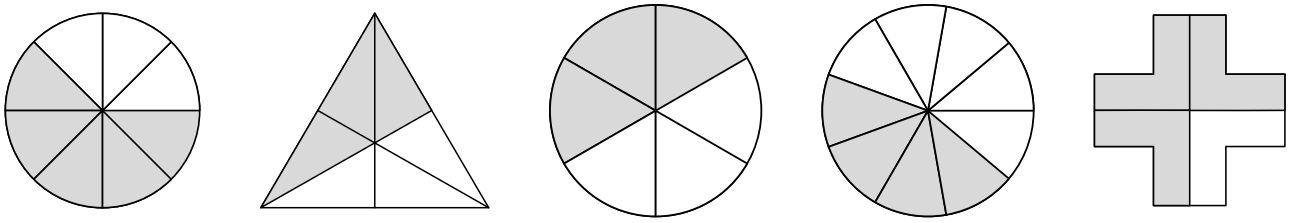

Colour one half of each of the groups:

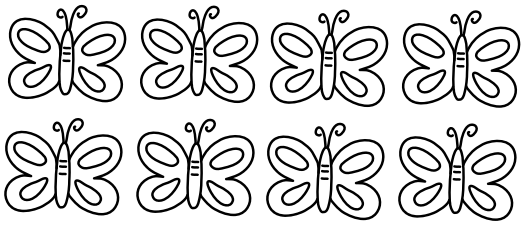

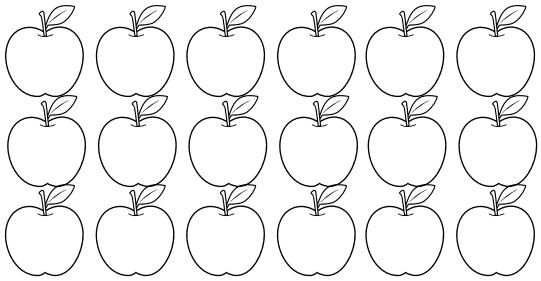

Colour half of each shape below:

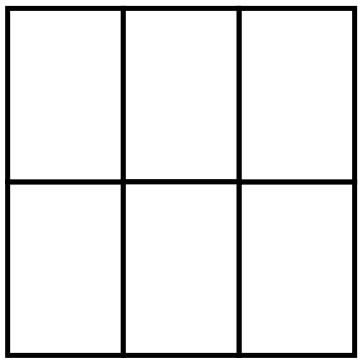

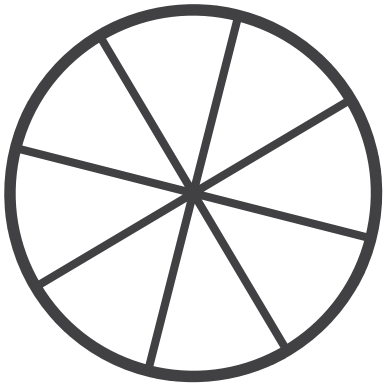

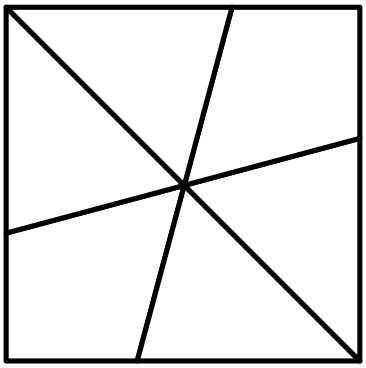

© LittleStarEducation.com. All rights reserved