Name: _____ **Date:** _____

Basic Addition with Pictures

Directions: Count the pictures. Add them. Write the answer clearly.

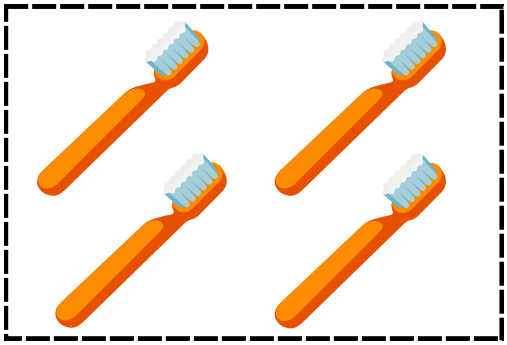

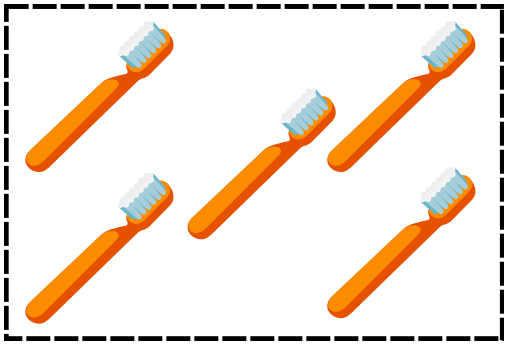

4 + 5 = ☐

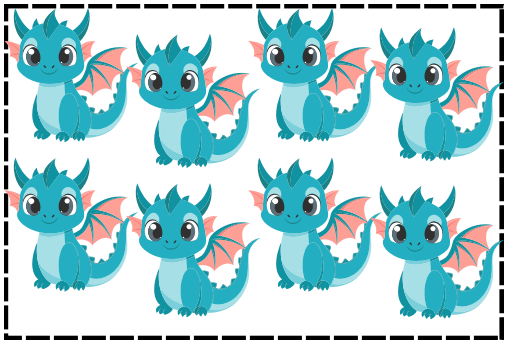

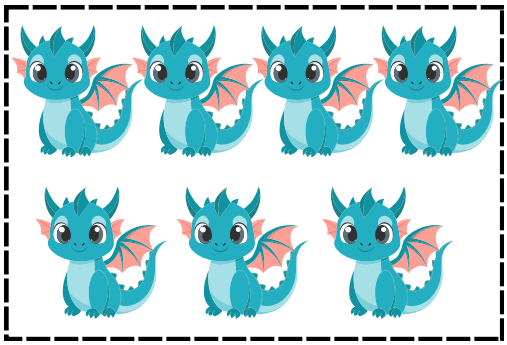

8 + 7 = ☐

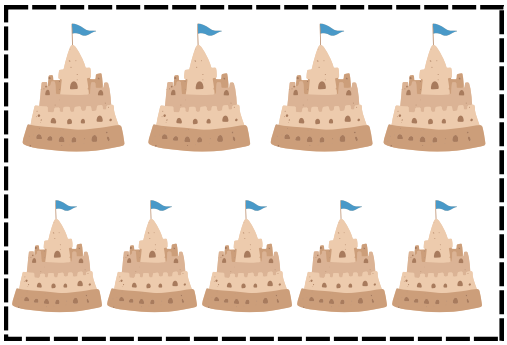

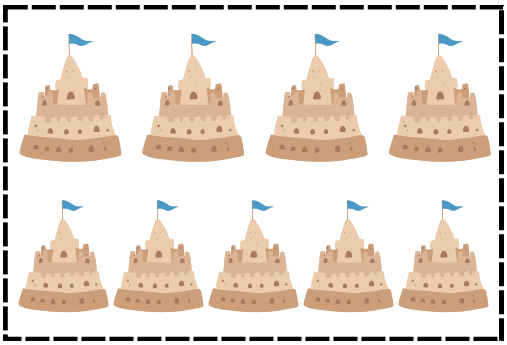

9 + 9 = ☐

© LittleStarEducation.com. All rights reserved

Name: _____ **Date:** _____

Basic Addition with Pictures

Directions: Count the pictures. Add them. Write the answer clearly.

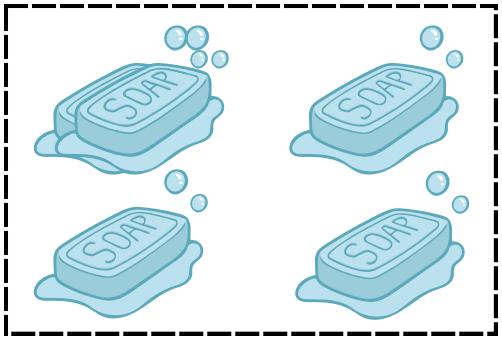

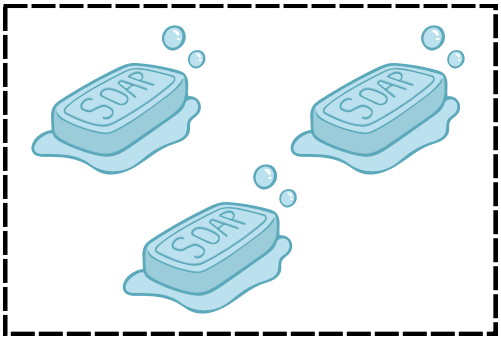

4 + 3 = ☐

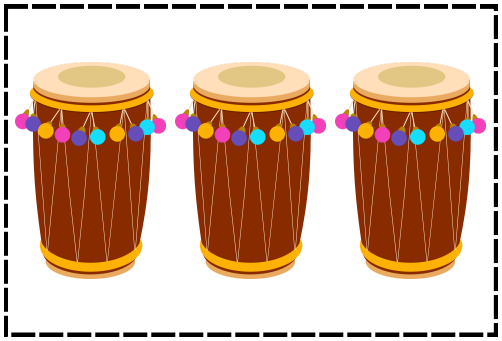

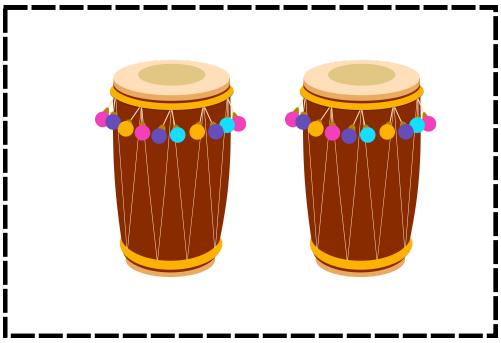

3 + 2 = ☐

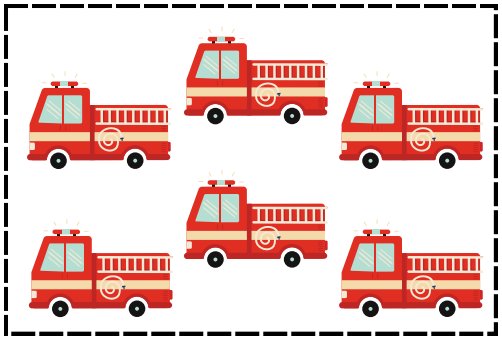

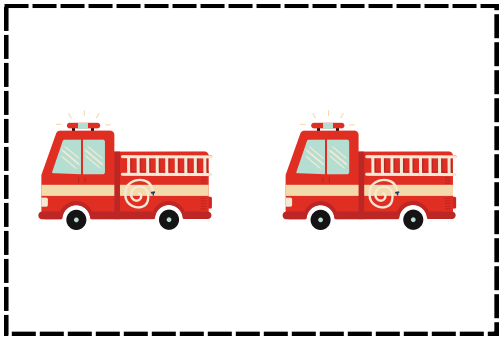

6 + 2 = ☐

© LittleStarEducation.com. All rights reserved

Name: _____ **Date:** _____

Basic Addition with Pictures

Directions: Count the pictures. Add them. Write the answer clearly.

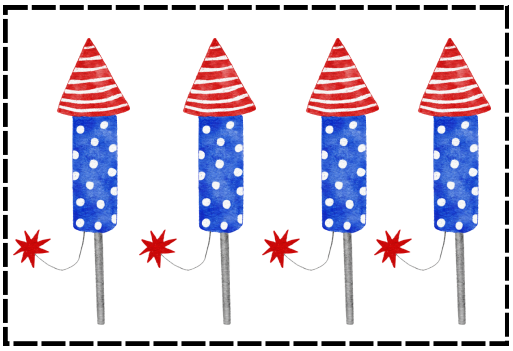

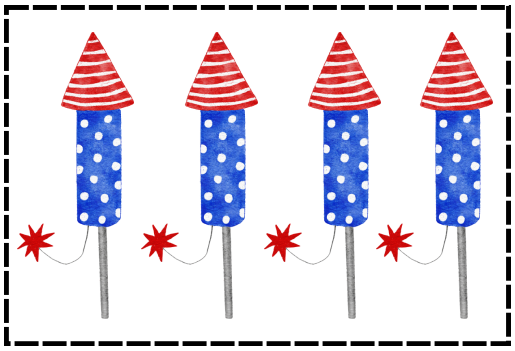

4 + 4 = ☐

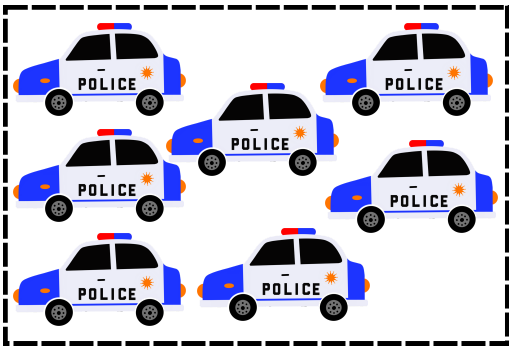

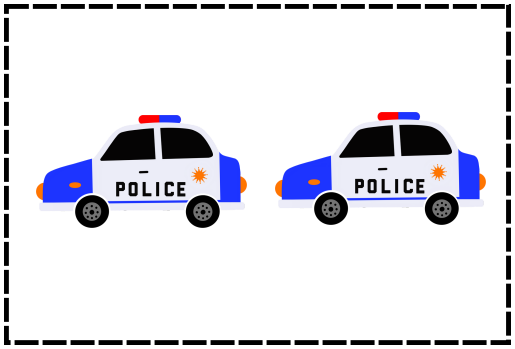

7 + 2 = ☐

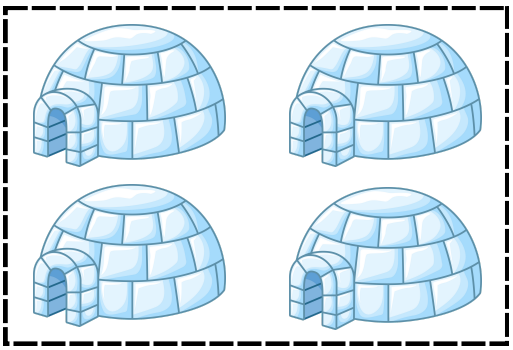

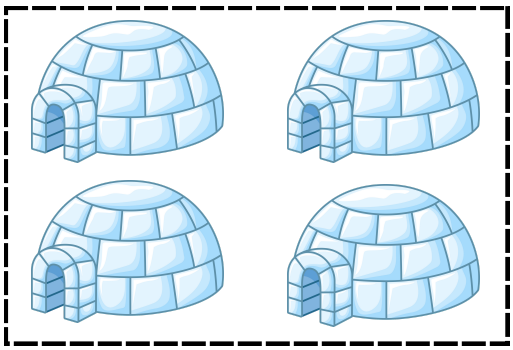

4 + 4 = ☐

© LittleStarEducation.com. All rights reserved

Name: _____ **Date:** _____

Basic Addition with Pictures

Directions: Count the pictures. Add them. Write the answer clearly.

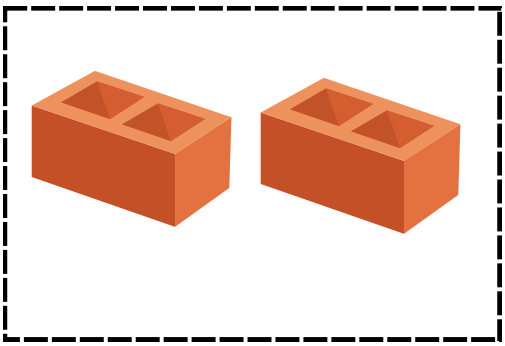

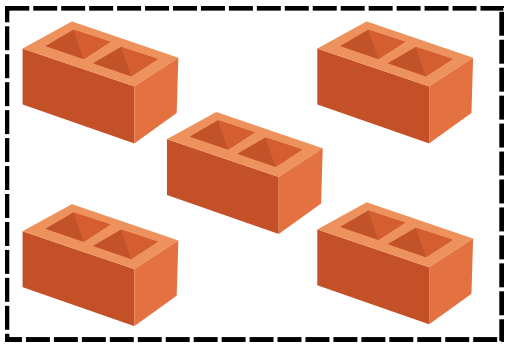

2 + 5 = ☐

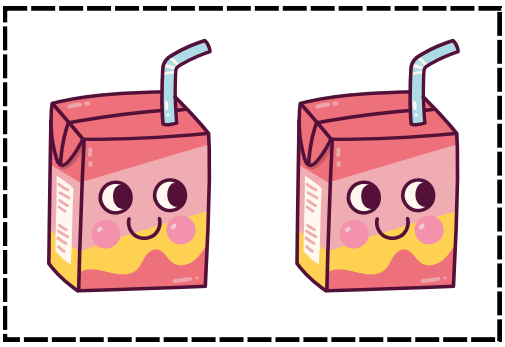

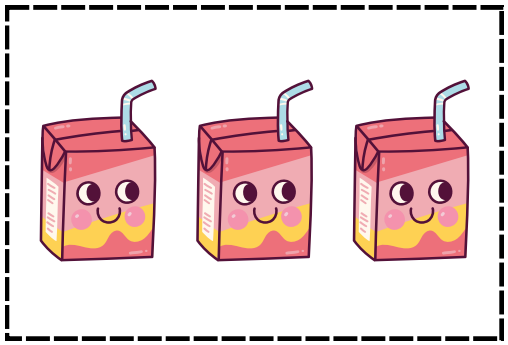

2 + 3 = ☐

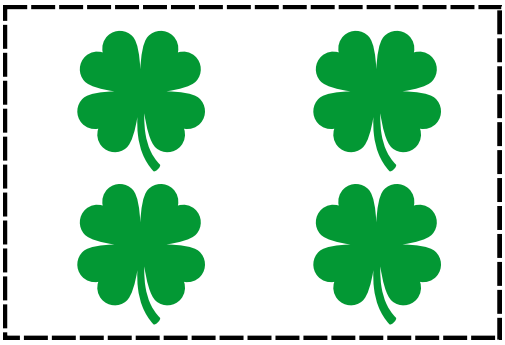

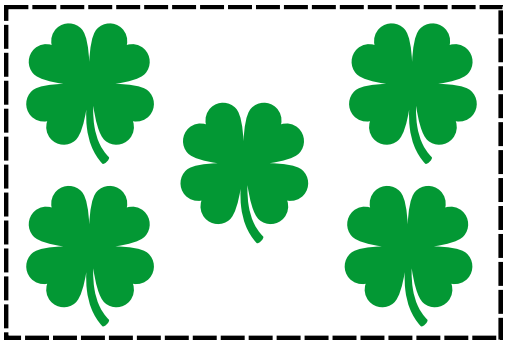

4 + 5 = ☐

© LittleStarEducation.com. All rights reserved

Name: _____ **Date:** _____

Basic Addition with Pictures

Directions: Count the pictures. Add them. Write the answer clearly.

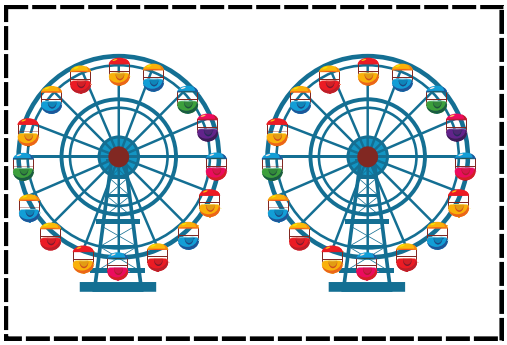

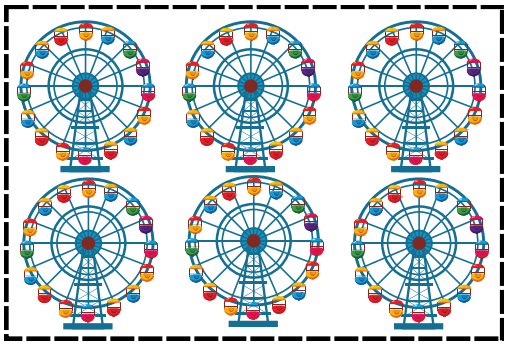

2 + 6 = ☐

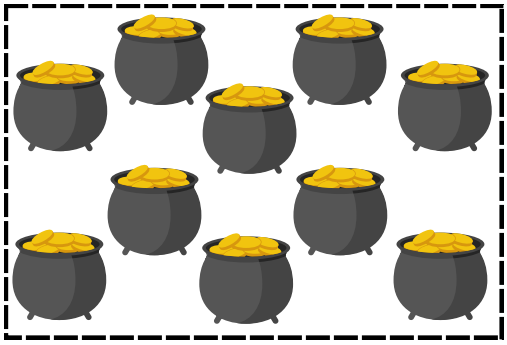

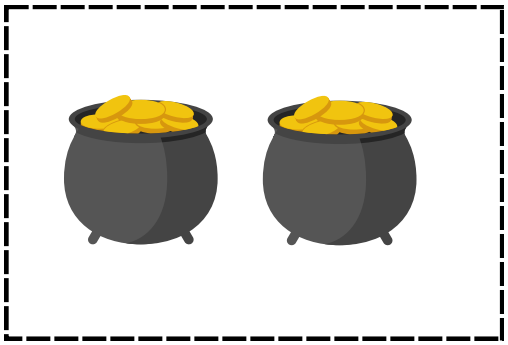

10 + 2 = ☐

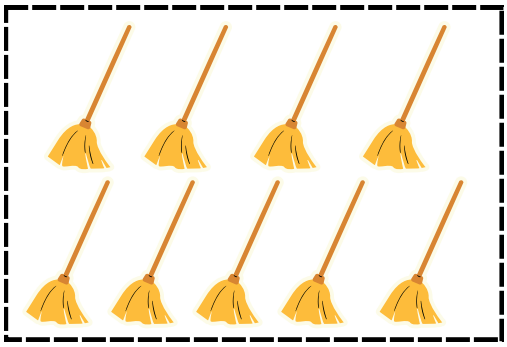

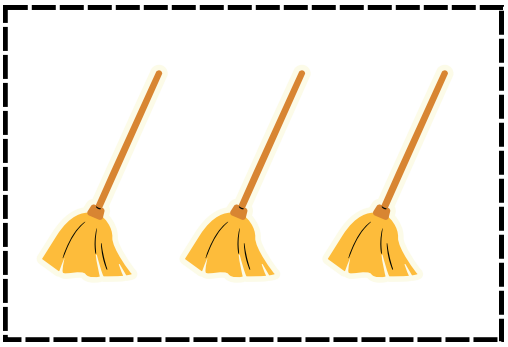

9 + 3 = ☐

© LittleStarEducation.com. All rights reserved