Name:_____Date:_____

Portion

Directions: Find the fraction for the colored part and encircle it.

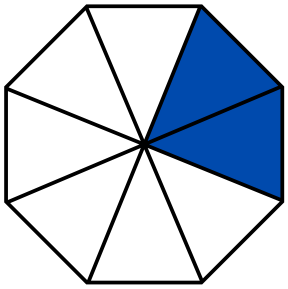	1/8	2/3	2/8
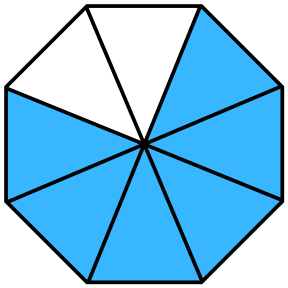	6/8	1/7	6/7
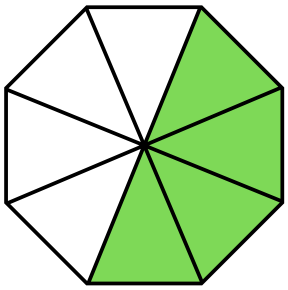	4/8	1/8	5/8
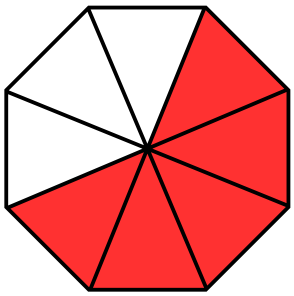	7/8	6/8	5/8

© LittleStarEducation.com. All rights reserved