Name:_____Date:_____

Portion

Directions: Find the fraction for the colored part and encircle it.

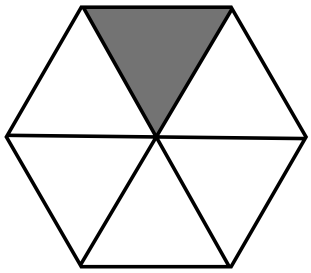	1/3	2/6	1/6
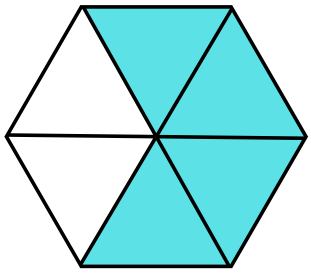	3/6	4/6	5/6
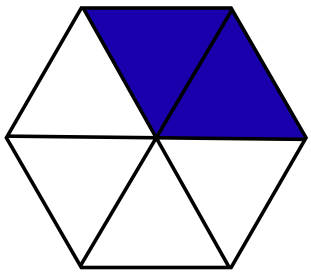	1/6	2/6	3/6
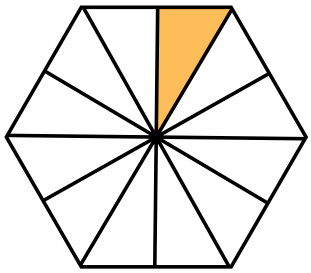	1/3	1/2	1/12

© LittleStarEducation.com. All rights reserved