Name:_____Date:_____

Portion

Directions: Find the fraction for the colored part and encircle it.

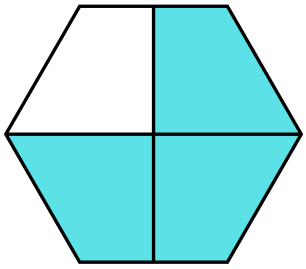	1/4 2/4 3/4
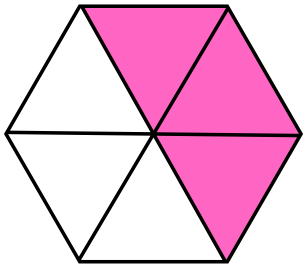	1/3 3/6 2/3
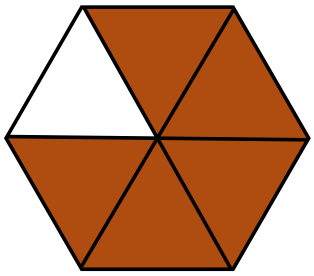	5/6 4/6 3/6
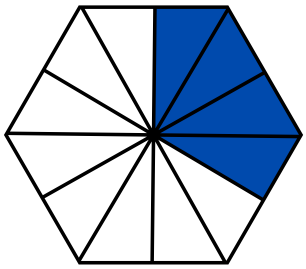	4/12 2/3 1/4

© LittleStarEducation.com. All rights reserved