FLOAT OR SINK?

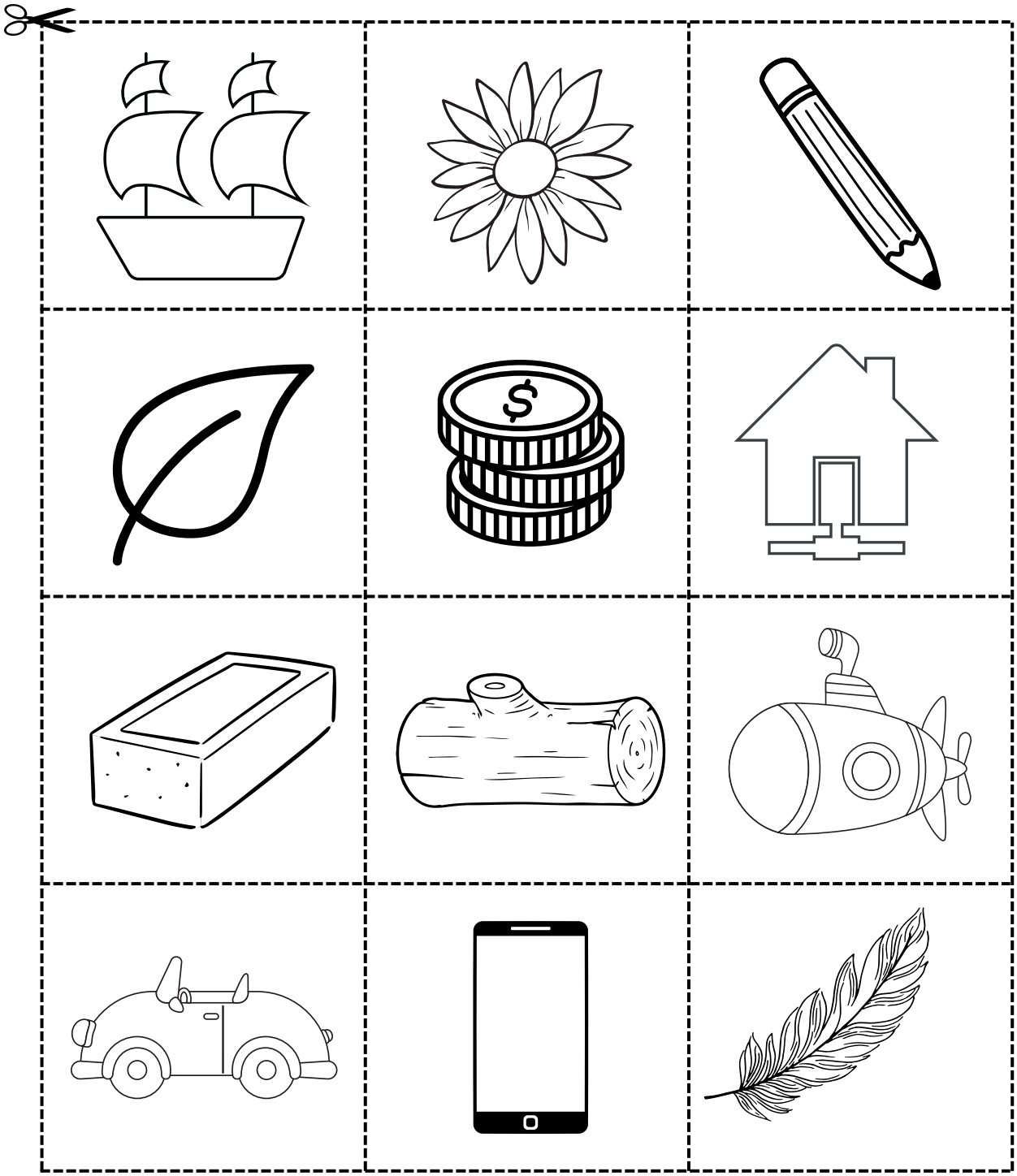

Cut out the images and sort them into two piles to show if they float or sink:

© LittleStarEducation.com. All rights reserved

FLOAT OR SINK?

Paste the images into the correct column:

FLOAT	SINK

© LittleStarEducation.com. All rights reserved