NAME:

Count and fill in the correct answer.

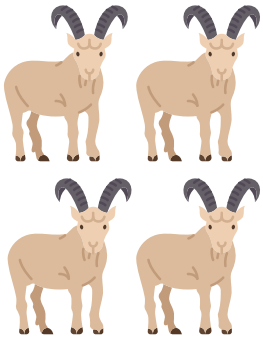

+

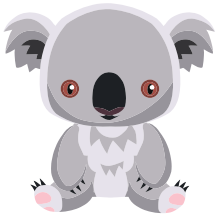

= ☐

☐ ☐

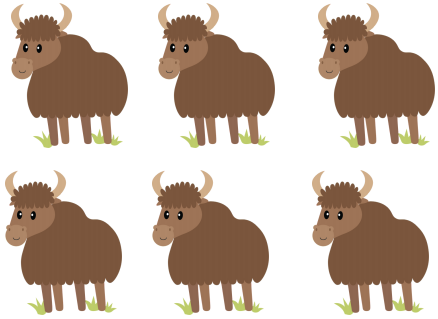

+

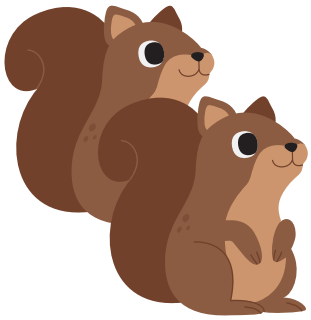

= ☐

☐ ☐

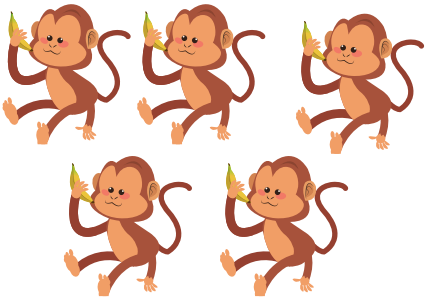

+

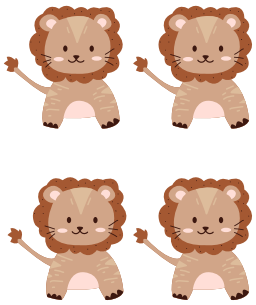

= ☐

☐ ☐

NAME:

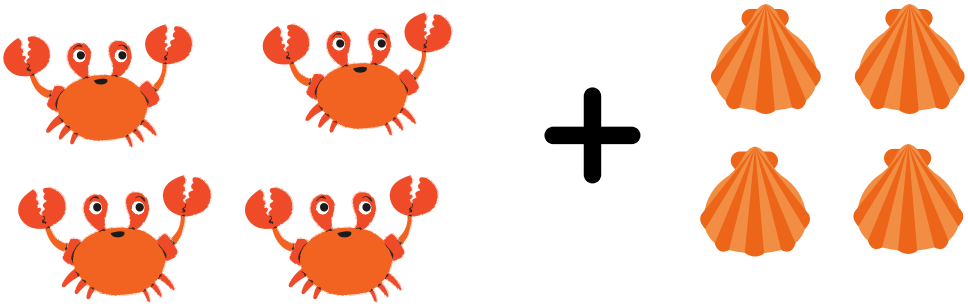

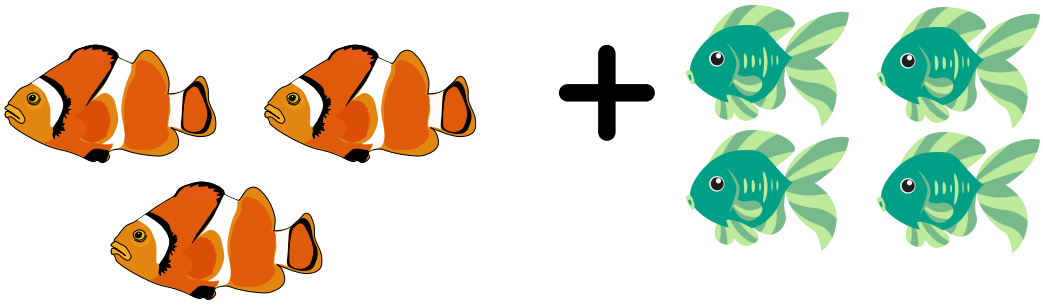

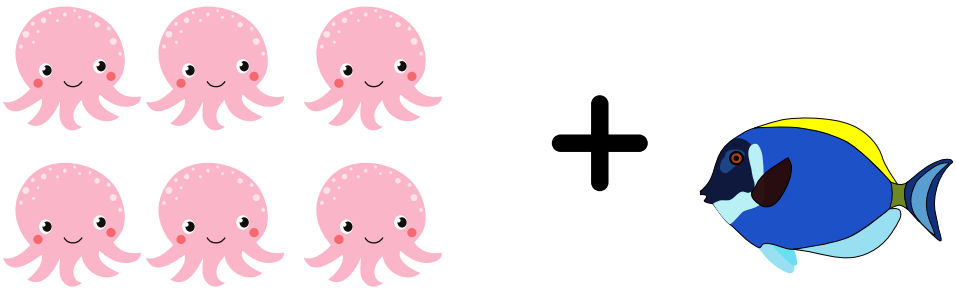

Count and fill in the correct answer.