Name: Class:

MULTIPLICATION ARRAYS

Look at the arrays and write the correct equations.

a) _____ x _____= _____

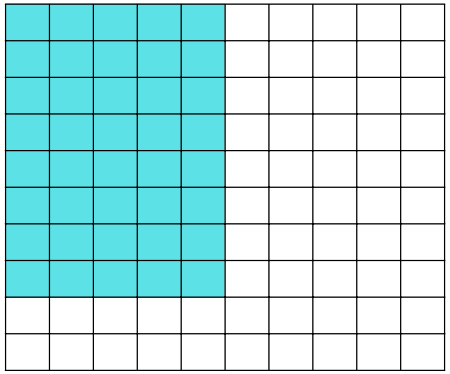

a) _____ x _____= _____

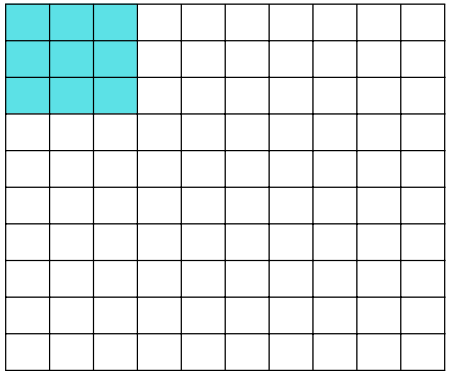

a) _____ x _____= _____

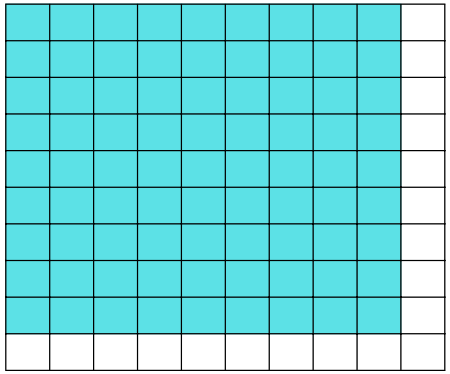

a) _____ x _____= _____

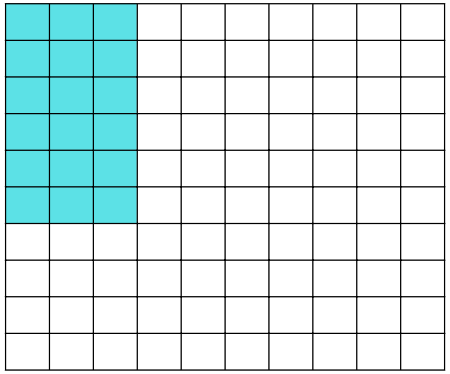

a) _____ x _____= _____

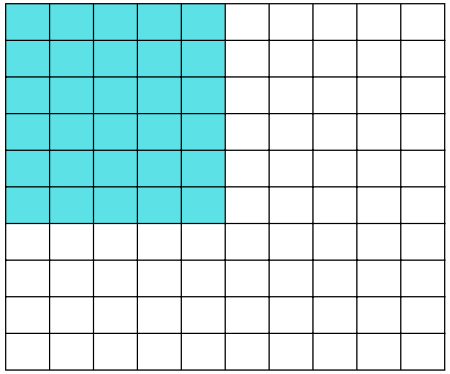

a) _____ x _____= _____

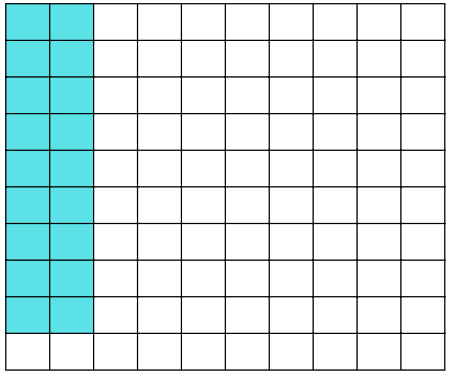

© LittleStarEducation.com. All rights reserved

Name: Class:

MULTIPLICATION ARRAYS

Look at the arrays and write the correct equations.

a)

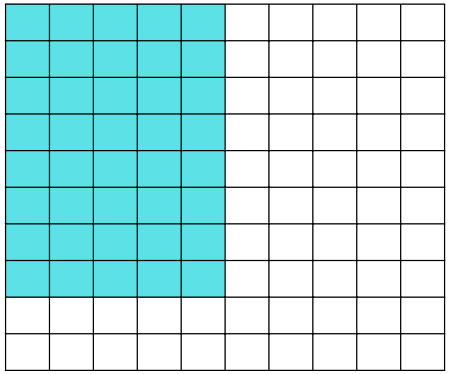

5 x 8 = 40

a)

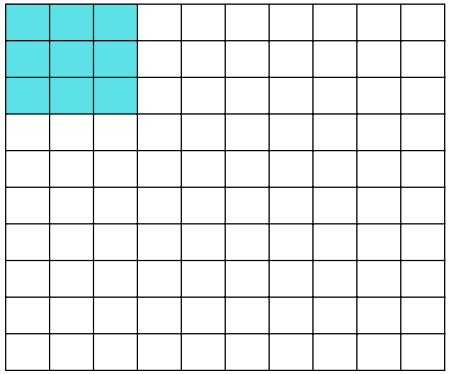

3 x 3 = 9

a)

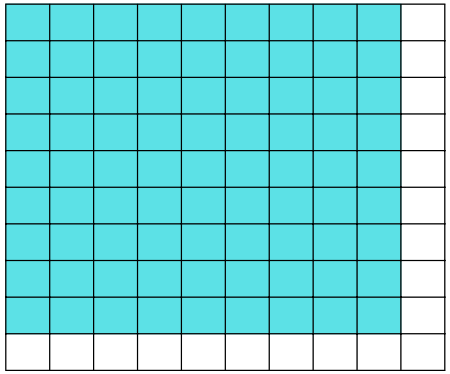

9 x 9 = 81

a)

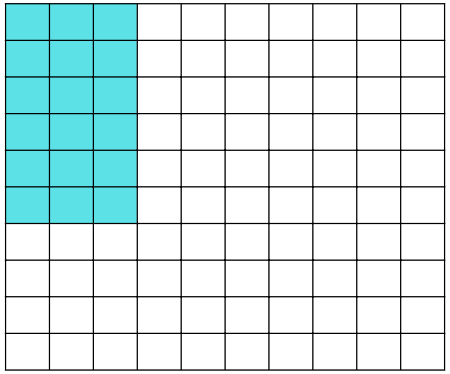

3 x 6 = 18

a)

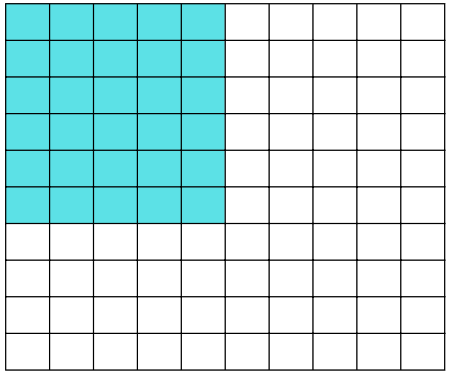

6 x 5 = 30

a)

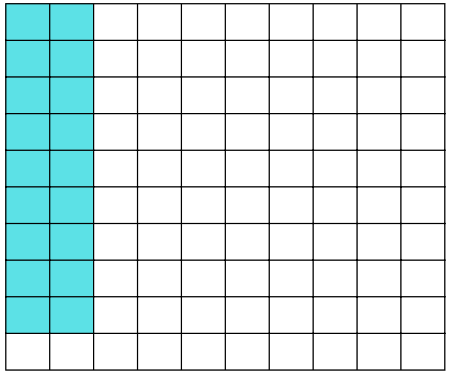

2 x 9 = 18

© LittleStarEducation.com. All rights reserved