Name: Grade: Date:

Multiplication Arrays

Look at the arrays and complete the multiplications

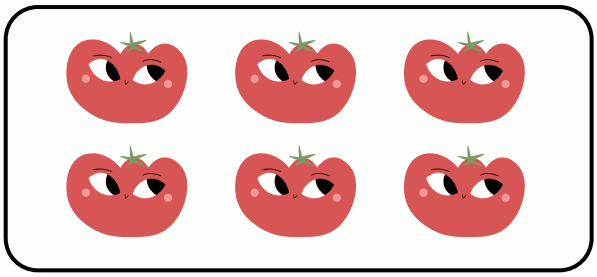

2 x ☐ = 6

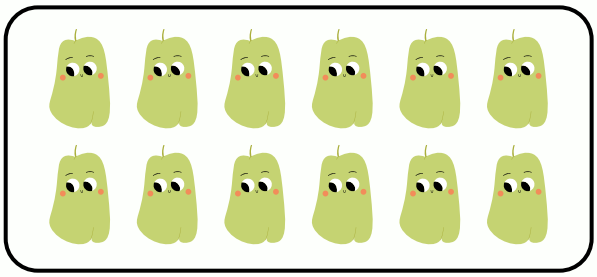

2 x ☐ = 12

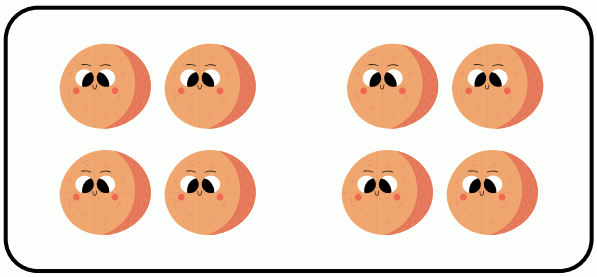

2 x ☐ = 8

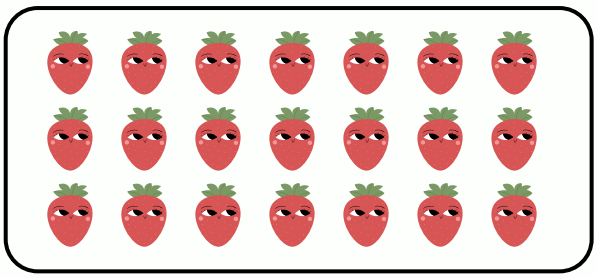

3 x ☐ = 21

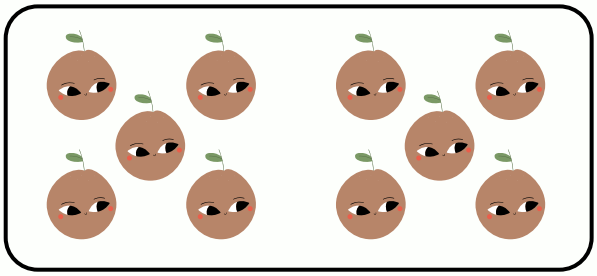

2 x ☐ = 10

© LittleStarEducation.com. All rights reserved

Name: Grade: Date:

Multiplication Arrays

Look at the arrays and complete the multiplications

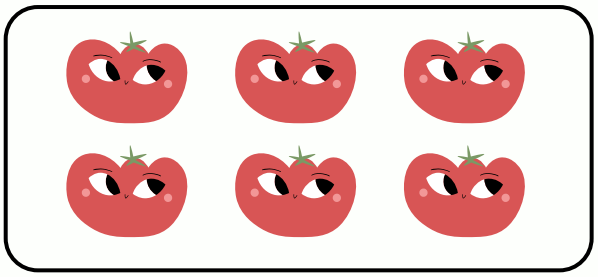

☐ x ☐ = ☐

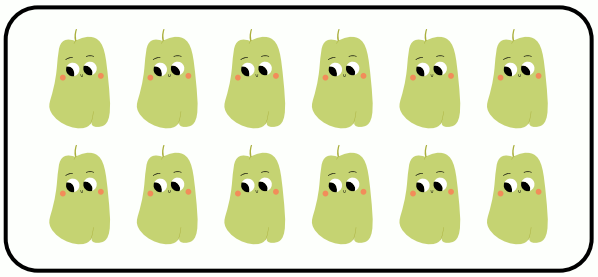

☐ x ☐ = ☐

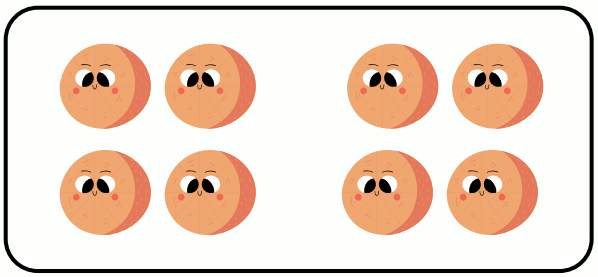

☐ x ☐ = ☐

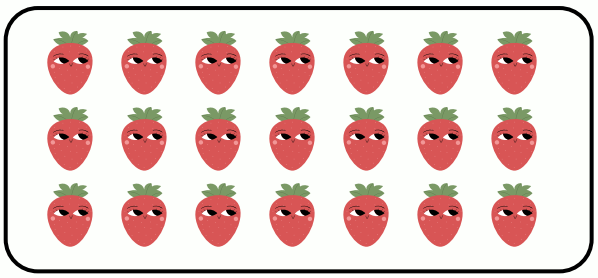

☐ x ☐ = ☐

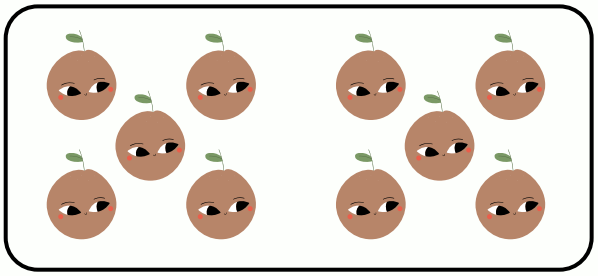

☐ x ☐ = ☐

© LittleStarEducation.com. All rights reserved

Name: Grade: Date:

Multiplication Arrays

Look at the arrays and complete the multiplications

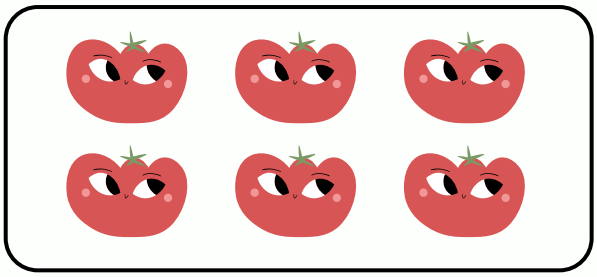

2 x ☐ = 6

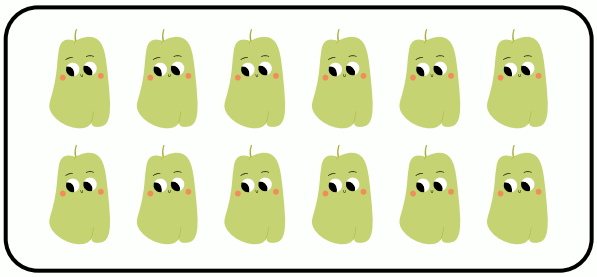

2 x ☐ = 12

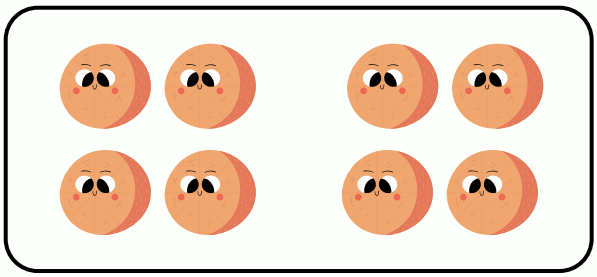

2 x ☐ = 8

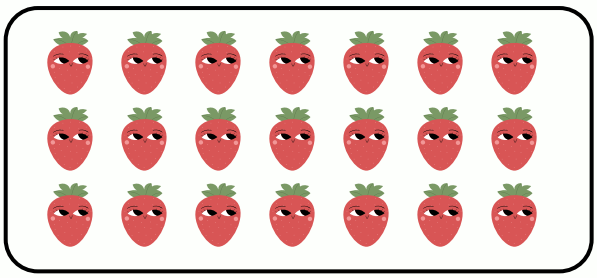

3 x ☐ = 21

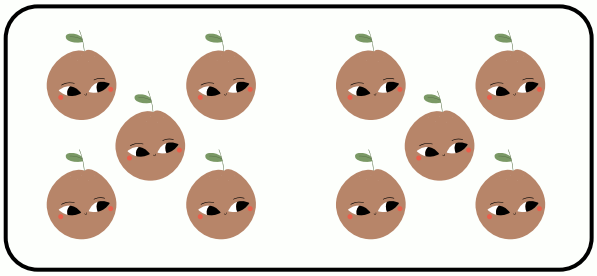

2 x ☐ = 10

© LittleStarEducation.com. All rights reserved

Name: Grade: Date:

Multiplication Arrays

Look at the arrays and complete the multiplications

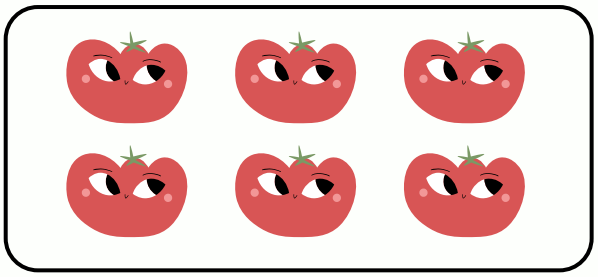

☐ x ☐ = ☐

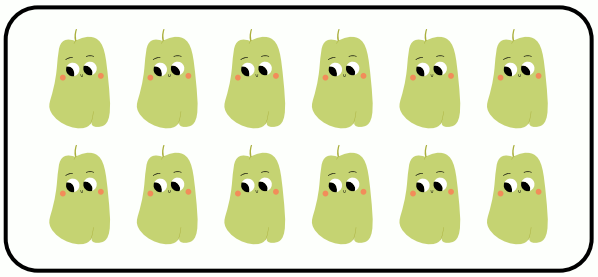

☐ x ☐ = ☐

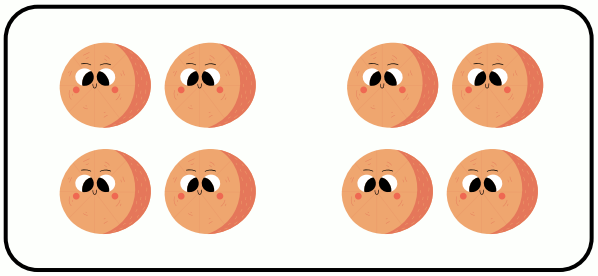

☐ x ☐ = ☐

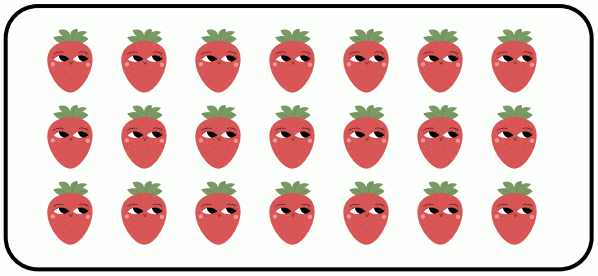

☐ x ☐ = ☐

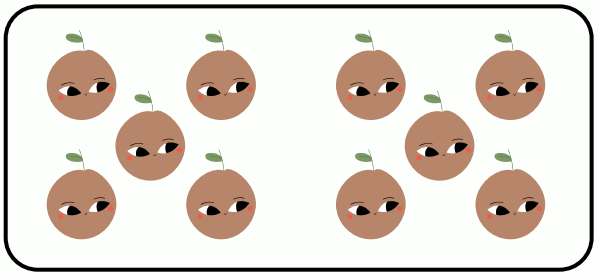

☐ x ☐ = ☐

Name: Grade: Date:

Multiplication Arrays

ANSWER KEYS

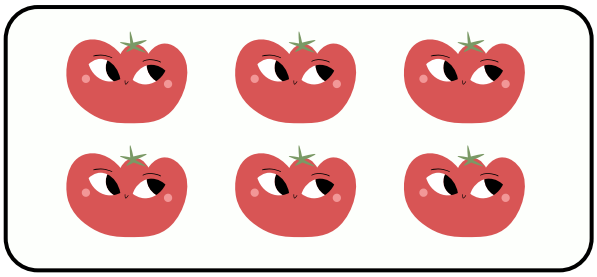

2 x 3 = 6

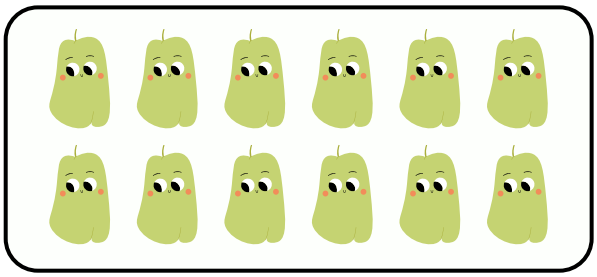

2 x 6 = 12

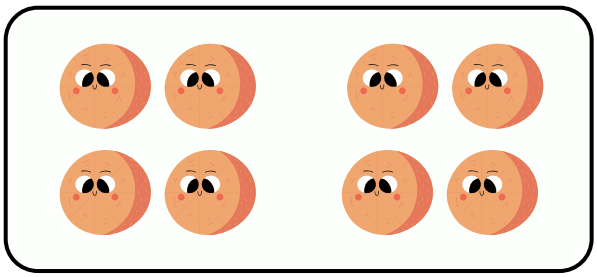

2 x 4 = 8

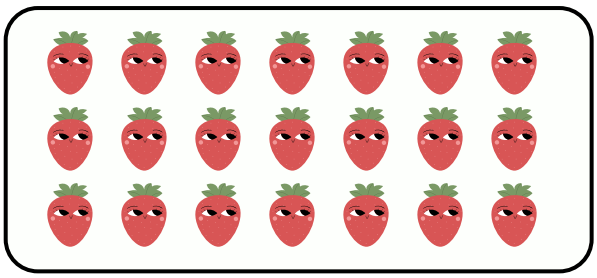

3 x 7 = 21

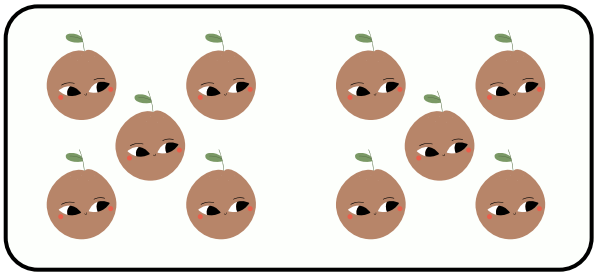

2 x 5 = 10

© LittleStarEducation.com. All rights reserved

Resource Page

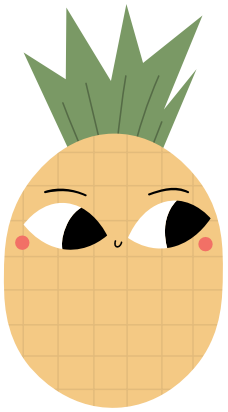
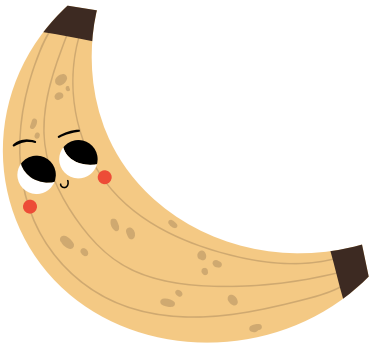
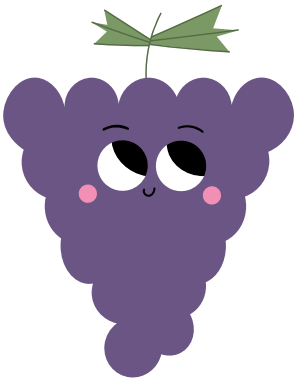
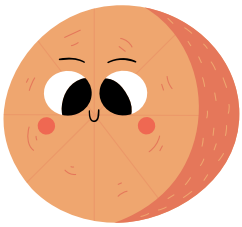
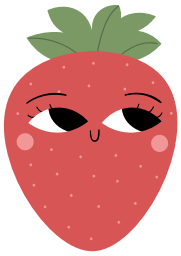
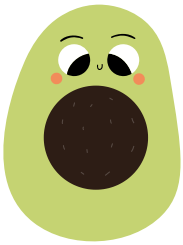
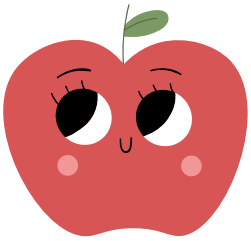
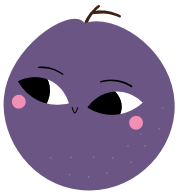
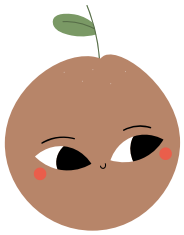
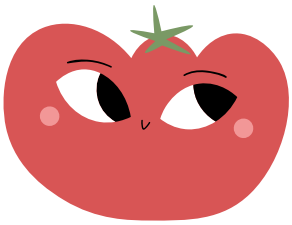
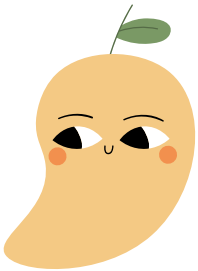

© LittleStarEducation.com. All rights reserved